Please write clearly in block capitals.

Centre number | | | | | | Candidate number | | | | |

Surname _____

Forename(s) _____

Candidate signature _____

I declare this is my own work.

Functional Skills Level 1
MATHEMATICS

Paper 2 Calculator

Time allowed: 1 hour 30 minutes

Materials

For this paper you must have:
- a calculator
- mathematical instruments.

Instructions
- Use black ink or black ball-point pen. Draw diagrams in pencil.
- Answer **all** questions.
- You must answer the questions in the spaces provided. Do not write outside the box around each page or on blank pages.
- If you need extra space for your answer(s), use the lined pages at the end of this book. Write the question number against your answer(s).
- Do all rough work in this book. Cross through any work you do not want to be marked.
- State the units of your answer where appropriate.

Information
- The marks for questions are shown in brackets.
- The maximum mark for this paper is 60.
- You may ask for more answer paper, graph paper and tracing paper. These must be tagged securely to this answer book.

Advice

In all calculations, show clearly how you work out your answer.

For Examiner's Use	
Question	Mark
1–8	
9	
10	
11	
12	
TOTAL	

Do not write outside the box

Section A

Answer **all** questions in the spaces provided.

1

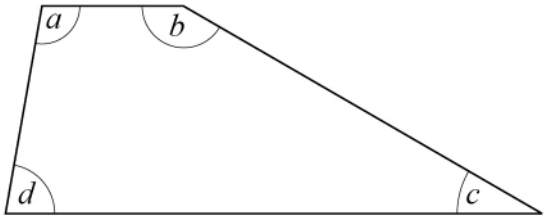

Which angle measures 30° ?

[1 mark]

Answer _____

2

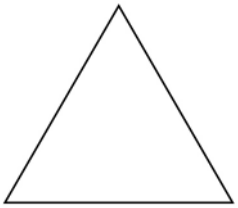

How many lines of symmetry does the equilateral triangle have?

[1 mark]

Circle your answer.

1 2 3 6

Do not write outside the box

3 Write in words 91 072

[1 mark]

4 One card is chosen at random from these eight number cards.

4	3	1	5	1	0	2	4

Write down the probability that the number on the card is **less than** 2

[1 mark]

Answer _____

5 Put the following decimals in order, starting with the **largest**.

[2 marks]

0.219 0.25 0.2 0.206

Answer _____ , _____ , _____ , _____

Do not write outside the box

6 Round 9.3583 to 2 decimal places

[1 mark]

Answer _____

7 Increase £126.80 by 15%

[3 marks]

Answer £ _____

Do not write outside the box

8

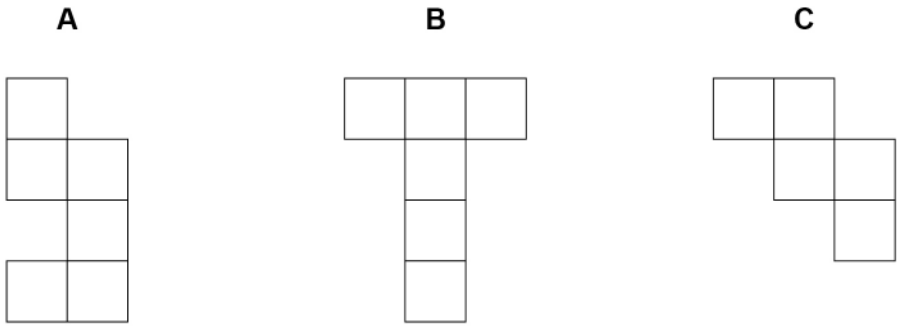

Complete the table for the diagrams below.

[2 marks]

Description	Diagram letter
Net of a cube-shaped box with a lid	
Net of a cube-shaped box without a lid	

12

Turn over for the next section

Do not write outside the box

Section B

Answer **all** questions in the spaces provided.

9 **Soup**

Ross makes and sells soup.

9 (a) Ross is making carrot soup.

Here is the recipe.

Carrot soup

makes 2 litres

1.2 kg of carrots

1.4 litres of water

3 onions

Ross wants to make 3 litres of soup.

He already has 500 g of carrots.

Carrots are sold in 750 g packs.

How many packs of carrots does he need to buy?

You **must** show your working.

[5 marks]

Answer _____

Do not write outside the box

9 (b) Ross has a container in the shape of a cuboid.

Here are the dimensions of the container.

length	**width**	**height**
23 cm	15 cm	11 cm

Ross says,

"The container is large enough to hold the 3 litres of carrot soup."

Is Ross correct?

You **must** show your working.

1 litre = 1000 cm^3

[3 marks]

Question 9 continues on the next page

Do not write outside the box

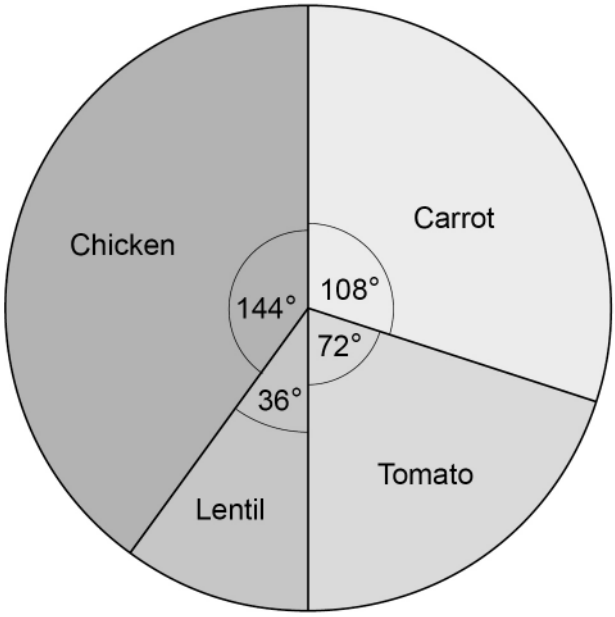

9 (c) Ross draws a pie chart to represent the soup he sold one week.

Ross sold 8 litres of **lentil** soup that week.

He sold the **chicken** soup for £3.49 per litre.

How much did he receive that week from selling **chicken** soup?

[4 marks]

Answer £ _____

12

Do not write outside the box

10 **Flooring**

Nikki wants to sand and varnish the wooden floors in her house.

10 (a) Nikki wants to hire a sanding tool for 3 days.

She sees adverts for sanding tool hire at two companies.

Tool hire depot	**EZ hire company**
£16 per day	£15 per day
3 days or more, 20% off the total cost	Hire for 3 days, 3rd day half price

Which company has the cheaper hire cost for 3 days?

You **must** show your working.

[6 marks]

Do not write outside the box

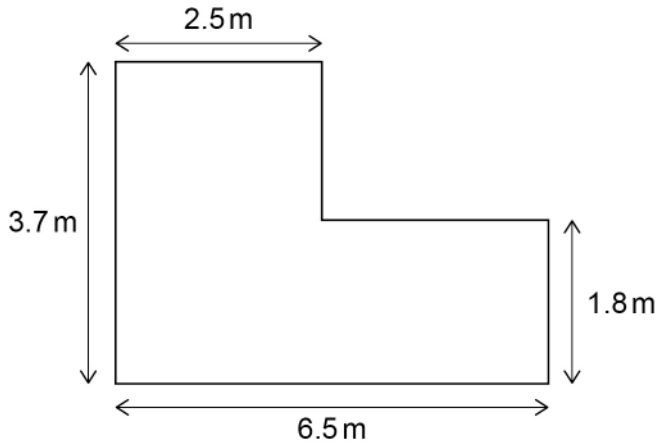

10 (b) The diagram shows a floor Nikki is going to varnish.

Not drawn accurately

Nikki needs 500 ml of varnish for each square metre of floor.

How much varnish does she need for this floor?

[5 marks]

Answer _____ ml

Do not write outside the box

10 (c) Nikki will take

- 45 minutes to sand the floor
- 20 minutes to clean the floor
- $1\frac{1}{2}$ hours to varnish the floor.

Nikki starts to sand the floor at 10.15 am

Will she have finished the work by 1 pm?

You **must** show your working.

[3 marks]

14

Turn over for the next question

Do not write outside the box

11 **Garden Centre**

Zola works for a garden centre.

11 (a) Zola asks 20 of the customers how many times they have visited in the past year.

She records the results in a tally chart.

The tally chart is shown, but four of the cells have not been filled in.

Number of visits	Tally	Frequency
1 – 3	卌 ||||	9
4 – 6	卌 |	
7 – 9		
10 – 12		2
		Total = 20

Draw a suitable diagram to represent the number of visits to the garden centre.

[6 marks]

Do not write outside the box

11 (b) Zola buys plants for her own garden.

She pays staff discount prices for the plants.

The table shows information about the plants she buys.

Plants	Normal price	Staff discount price
A rose bush	£19.95	£8.50
A pack of tulip bulbs	£10.50	£6.99
A lavender plant	£4.30	£2.50
A fruit tree	£48	£22.50

Zola says,

> "The total cost with the discount prices is **less than** half of the total cost with the normal prices."

Is she correct?

You **must** show your working.

[4 marks]

10

Do not write outside the box

12 **Electric Car**

Kofi wants to buy an electric car.

12 (a) Kofi can buy the car using **Option A** or **Option B**.

Option A	**Option B**
One payment of £32 549	Pay 10% of £32 549 and 48 monthly payments of £638

In total, how much **more** would **Option B** cost than **Option A**?

[5 marks]

Answer £ _____

Do not write outside the box

12 (b) Kofi asks an electrician to install a charging point outside his house for his car.

The electrician works out the cost of installation using this formula.

Cost of installation = Price of parts + £52.50 × Number of hours worked

The price of the parts is £794.85

Here are the hours the electrician worked.

Monday	9 am to 1 pm
Tuesday	3 pm to 5 pm

In total, how much is the cost of the installation?

[3 marks]

Answer £ _____

Do not write outside the box

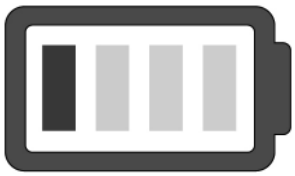

12 (c) Kofi buys the car.

The battery in the car can hold 80 kWh of energy.

One morning the battery is $\frac{1}{4}$ full.

The car uses 1 kWh of energy to travel 3.2 miles.

Kofi's work is 28 miles from his home by car.

Is there enough energy left in the battery for Kofi to drive to work **and back**?

You **must** show your working.

[4 marks]

12

END OF QUESTIONS

Do not write outside the box

There are no questions printed on this page

DO NOT WRITE ON THIS PAGE
ANSWER IN THE SPACES PROVIDED

Do not write outside the box

Question number	**Additional page, if required.** **Write the question numbers in the left-hand margin.**

Do not write outside the box

Question number	**Additional page, if required.** **Write the question numbers in the left-hand margin.**

Do not write outside the box

Question number	**Additional page, if required.** **Write the question numbers in the left-hand margin.**

Copyright information

For confidentiality purposes, all acknowledgements of third-party copyright material are published in a separate booklet. This booklet is published after each live examination series and is available for free download from www.aqa.org.uk.

Permission to reproduce all copyright material has been applied for. In some cases, efforts to contact copyright-holders may have been unsuccessful and AQA will be happy to rectify any omissions of acknowledgements. If you have any queries please contact the Copyright Team.

Copyright © 2022 AQA and its licensors. All rights reserved.