NCFE Entry Level 2 Functional Skills Qualification in Mathematics (603/5053/2)

Paper number:	Paper 12
Section A:	Non-calculator Test

Time allowed: 25 minutes

Learner instructions

- Answer **all** questions.
- Read each question carefully.
- Write your answers in the spaces provided.
- Show your working, as marks may be awarded for working.
- This shows you where to write your working and answers.
- State units in your answers, where appropriate.
- Check your work.

Learner information

- The maximum mark for this section is **8**.
- The marks available for **each** question are shown in brackets.

To be completed by the assessor		Mark
A	Activity 1	/ 8

Resources

You will need:

- a pen, with black or blue ink
- a pencil and eraser
- a 30 cm ruler.

Please complete the details below clearly and in BLOCK CAPITALS.

Learner name _____

Centre name _____

Learner number [ ] Centre number [ ]

Do not turn over until the assessor tells you to do so.

past paper

All of the material in this publication is © NCFE.

Activity 1: Country fair

Daisy works at the entrance to the fair.

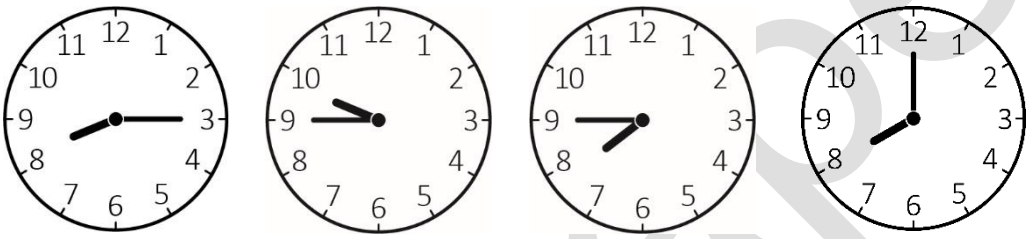

1 (a) Daisy starts working at quarter to eight.

Which clock shows quarter to eight?

Tick (✓) your answer.

[1 mark]

A ( ) **B ( )** **C ( )** **D ( )**

1 (b) Daisy counts the people that enter the fair.

In the morning 86 people entered.

In the afternoon 67 people entered.

How many people entered the fair in total?

Show your working.

[2 marks]

past paper

1 (c) Daisy buys a pizza for lunch.

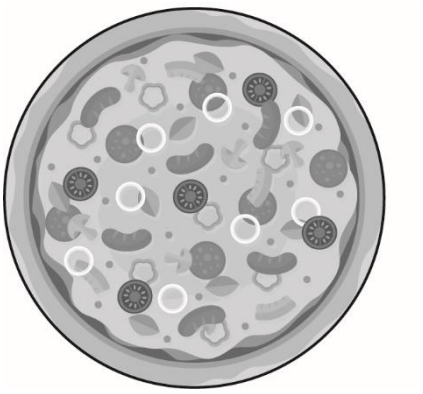

She eats this much.

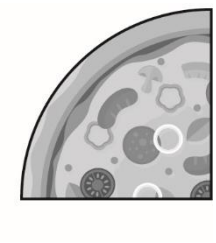

What fraction of the pizza does Daisy eat?

[1 mark]

past paper

Please turn over

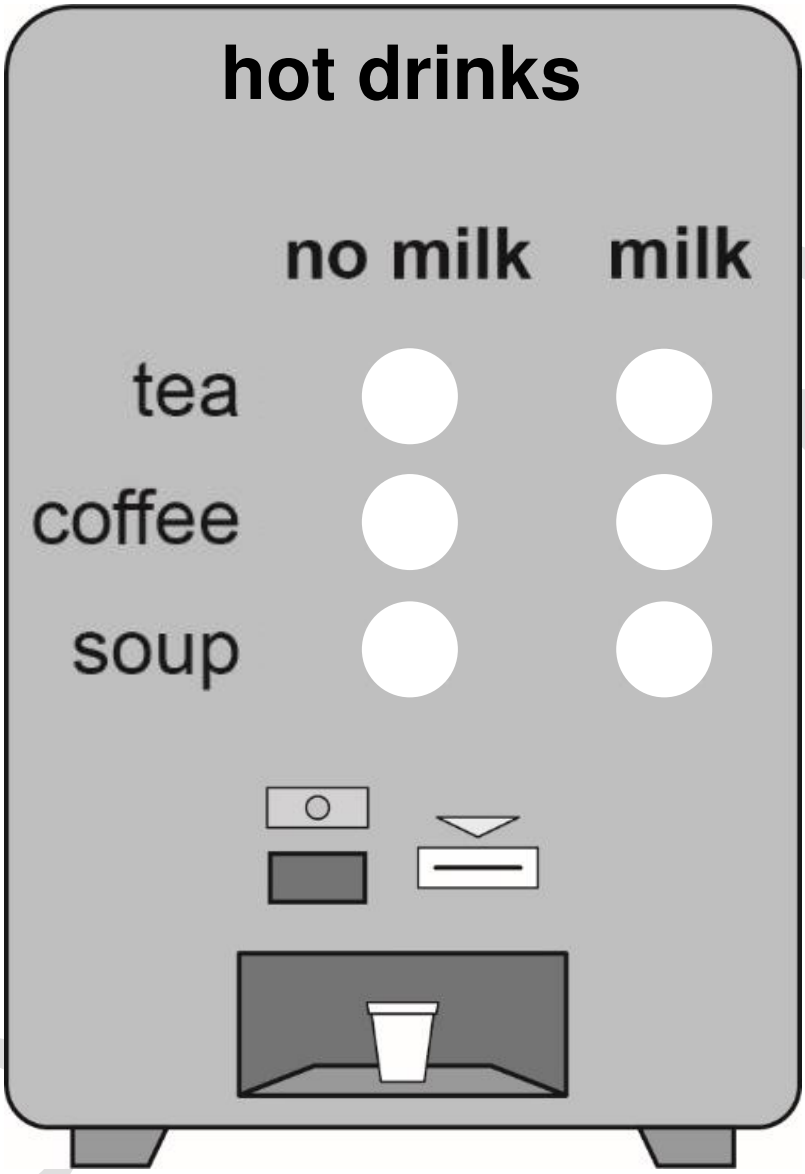

1 (d) Daisy buys a drink from a machine.

She chooses coffee with milk.

Daisy presses one button on the machine.

Tick (✓) the button she must press.

[1 mark]

paper

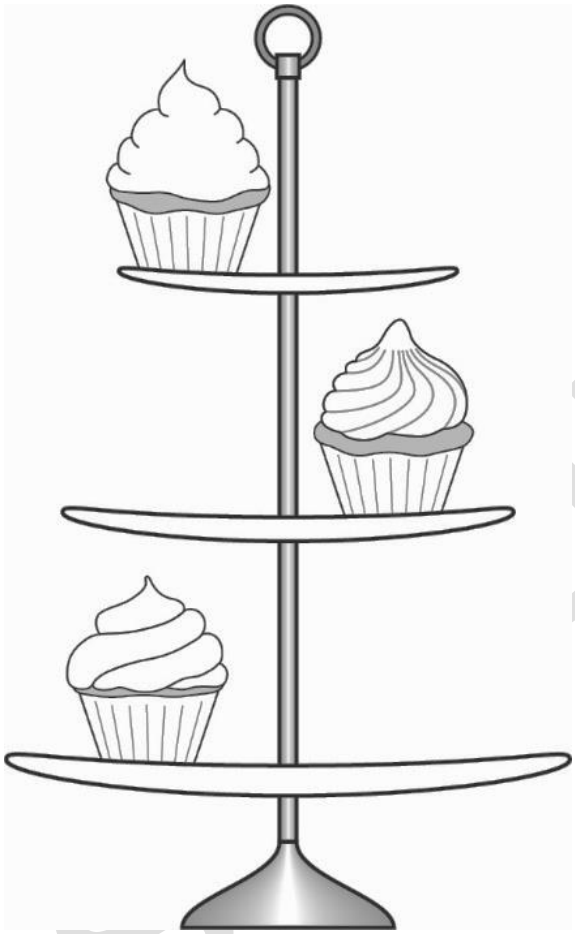

1 (e) Daisy buys a cake.

She buys the cake on the top tier of the cake stand.

Tick (✓) the cake on the top tier of the cake stand.

[1 mark]

pastpaper

Please turn over

1 (f) Daisy works nine hours in one day.

She earns £7 an hour.

How much does Daisy earn in one day?

[2 marks]

[Total marks: 8]

This is the end of Section A.

past paper

This page is intentionally left blank.

past paper