Functional Skills
Mathematics Assessment
Entry Level 1

There are 2 sections in this assessment, Part A and Part B.

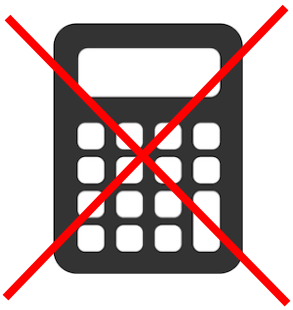

Learner name

_____

Run ID

_____

Learner signature

_____

Centre

_____

Assessment date

_____

Part A - Non-calculator

You have 20 minutes to complete this section.

You <u>must not</u> use a calculator.

Instructions to learners

Part A: Non-calculator

You will need a pen, pencil and a ruler.

Use only blue or black ink. Pencil **<u>must only</u>** be used for drawing.

You can write or draw to show your answers.

You have **20 minutes** to complete **Part A**.

Question 1

Put these numbers in order from the smallest to the largest.

13 7 8

Write your answer in the box below. **(1 mark)**

Answer_____

Question 2

Fill in the missing number. **(1 mark)**

3 + ☐ = 9

Question 3

Hilary wants to work out 12 take away 5.

Complete the sum Hilary would use? **(1 mark)**

			=	7

Question 4

Harry wants to buy a bracelet.
Harry saves £7 in January.
He saves £5 in February.

How much money has Harry saved?

Show your working out and write your answer in the box below. **(2 marks)**

Answer_____

End of Part A
Non-calculator

The invigilator will collect this section when the assessment time has ended.

The section must be collected by the invigilator before proceeding to Part B.

NOCN Group
Acero Building
1 Concourse Way
Sheaf Street
Sheffield
S1 2BJ

Ofqual Approved
©NOCN

Functional Skills
Mathematics Assessment
Entry Level 1

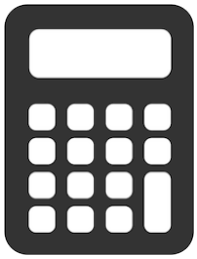

Learner name

_____

Run ID

_____

Learner signature

_____

Centre

_____

Assessment date

_____

Part B - Calculator

You have 1 hour to complete this section.

You may use a calculator.

Instructions to learners

Part B: Calculator

You will need a pen, pencil, ruler and a calculator.

Use only blue or black ink. Pencil **must only** be used for drawing.

You can write or draw to show your answers.

You have **1 hour** to complete **Part B**.

Question 5

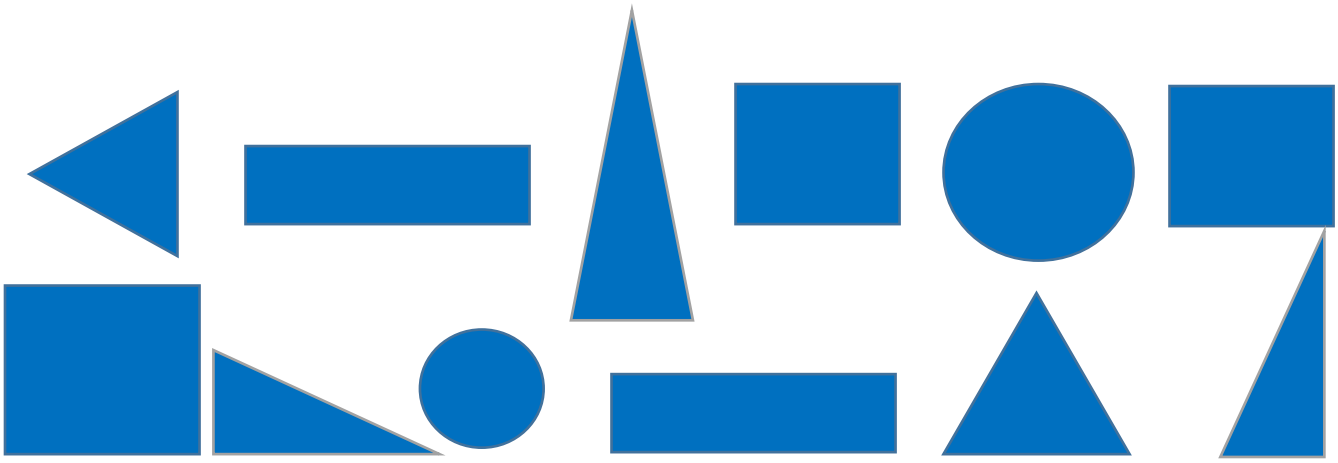

Tick all of the triangles.

(1 mark)

Question 6

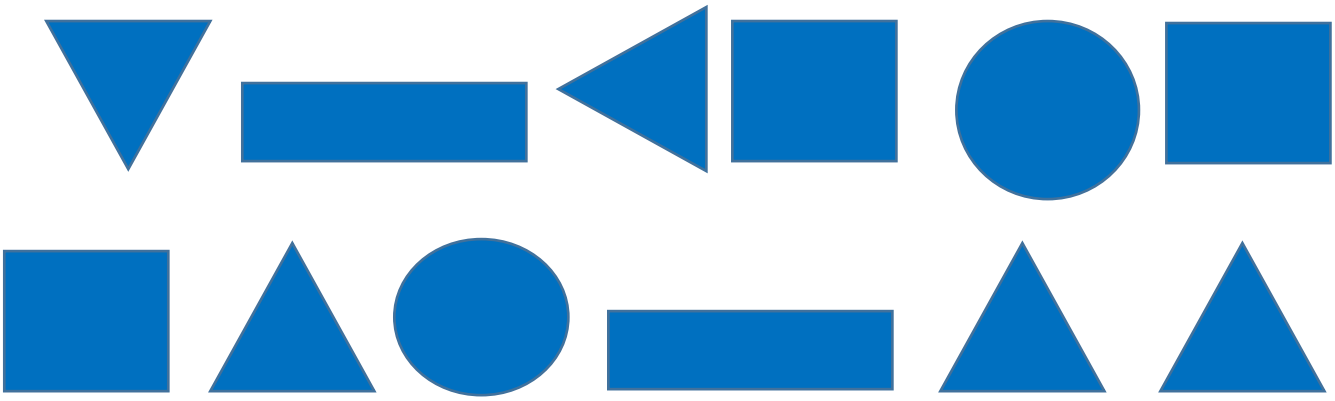

How many shapes have 4 sides?

Write your answer in the box below. **(1 mark)**

Answer_____

Question 7

Nikita pays £6 for a new plant.

She pays using a £5 note and one coin.

What coin will she use?

Use the correct symbol for money.

Write your answer in the box below. **(2 marks)**

Answer_____

Question 8

Nina has baked 18 muffins.

Her brother has eaten 3.

How many muffins are left?

Show your working out and write your answer in the box below. **(2 marks)**

Answer_____

Question 9

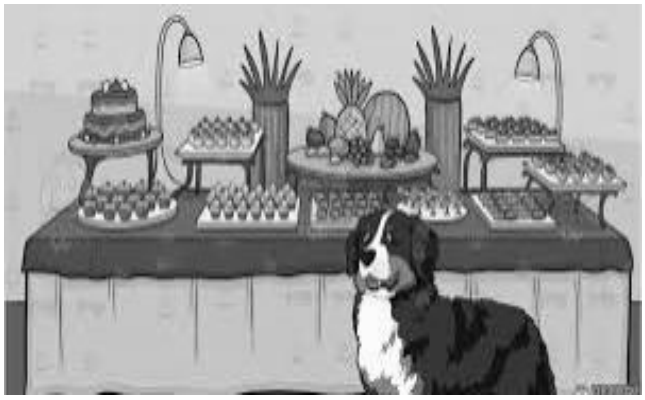

Natasha wants to take her dog for a walk.

Where is the dog in the picture? Circle the correct answer.

(1 mark)

- to the left of the table
- in front of the table
- to the right of the table
- under the table

Question 10

Sam has been shopping. Here is the receipt.

Receipt

Carrot	4p
Apples	16p
Bread roll	19p
Grapes	9p

Which item cost the most?

Write your answer in the box below. **(1 mark)**

Answer_____

Question 11

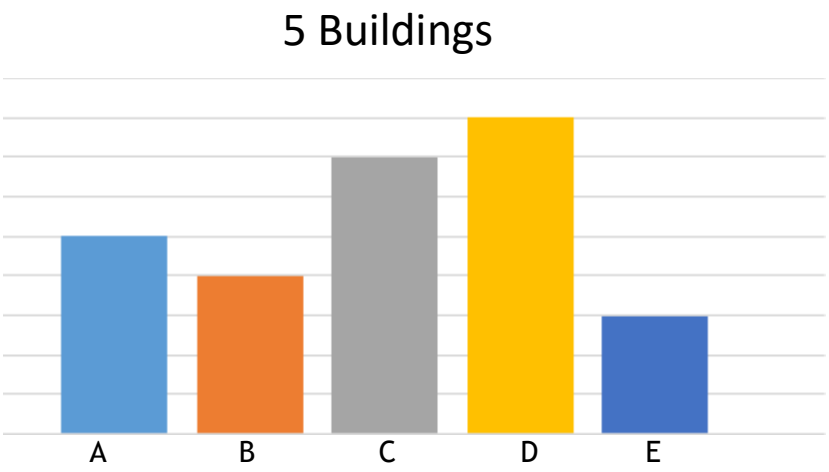

Pat sees this chart with 5 buildings.

Which building is the second tallest?

Write your answer in the box below. **(1 mark)**

Answer_____

Question 12

Samira asked people what mobile phone they have.

Here is her tally chart.

Apple	𝍸 𝍸
Samsung	𝍷
Other	𝍸 𝍷

How many people did Samira ask?

Show your working out and write your answer in the box below. **(2 marks)**

Answer_____

Question 13

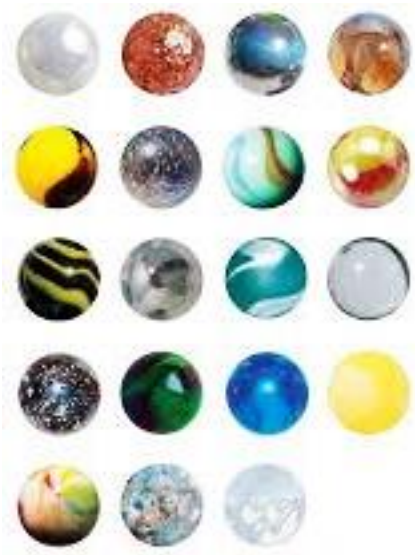

Roland has these marbles.

He wants to give 20 to his friend.

Does he have enough marbles?

Give a reason for your answer.

Write your answer and reason in the box below. **(2 marks)**

Answer_____

Reason_____

Question 14

Ahmed goes camping for 4 nights.

He arrives on Thursday.

What day does he leave?

Show your working out and write your answer in the box below. **(1 mark)**

Answer_____

Question 15

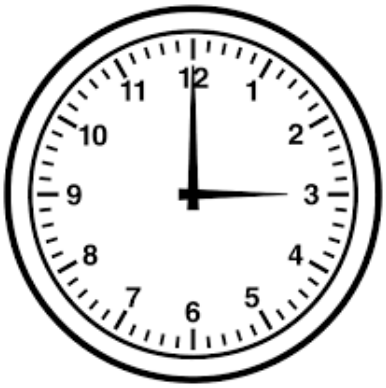

What time does the clock show? Write your answer in the box below.

(1 mark)

End of Part B
Calculator

The invigilator will collect this section when the assessment time has elapsed.

End of Assessment.

NOCN Group
Acero Building
1 Concourse Way
Sheaf Street
Sheffield
S1 2BJ

Ofqual Approved
©NOCN

Functional Skills
Mathematics Assessment
Entry Level 1
Marking Sheet

Questions	Available marks	1st Marker	2nd Marker
Q1	1		
Q2	1		
Q3	1		
Q4	2		
Q5	1		
Q6	1		
Q7	1		
Q8	2		
Q9	1		
Q10	1		
Q11	1		
Q12	2		
Q13	2		
Q14	2		
Q15	1		
Total	20		

Marker's name and date

_____

Moderator's name and date (if sampled)

_____

Comments from Marker

_____

_____

_____

_____