PASS FUNCTIONAL SKILLS

Functional Skills Model Solutions

PassFunctionalSkills.co.uk

Book Functional Skills Exams

See our Functional Skills Course

More Free Revision Materials

Maths Level 2

Maths Level 1

English Level 2

English Level 1

passfunctionalskills.co.uk

ENTRY LEVEL 2 FUNCTIONAL SKILLS MATHS – PART A

openawards

QUESTION PAPER

SAMPLE ASSESSMENT MATERIAL

Learner name:	*Auto-filled by XAMS*
Learner number:	*Auto-filled by XAMS*
Your Signature:	
Today's date:	*Auto-filled by XAMS*

Total marks available: **7** marks

Time limit: **25 minutes**

You need:

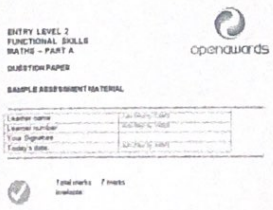

This **question** and **answer paper**

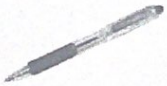

A **pen** with black or blue ink

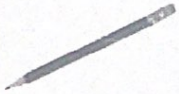

A **pencil** and an **eraser**

FUNCTIONAL SKILLS ONLINE COURSES

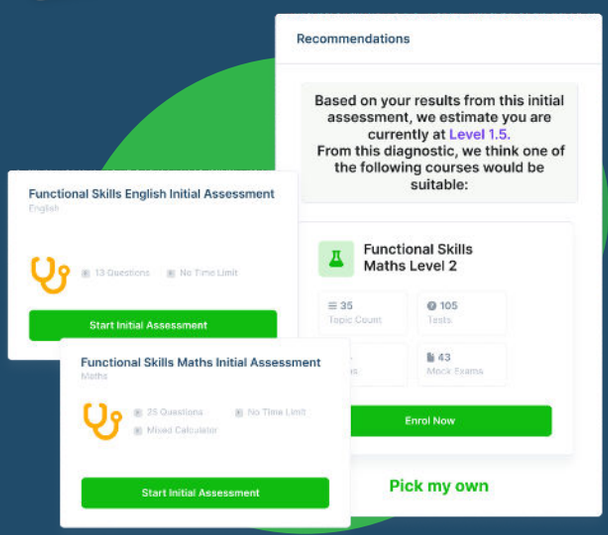

- Your answers are analysed to determine your Current Level
- Suggested courses for you to enrol on based on your calculated level
- Always know the level you are currently working at
- Determine when you are ready to sit your exam

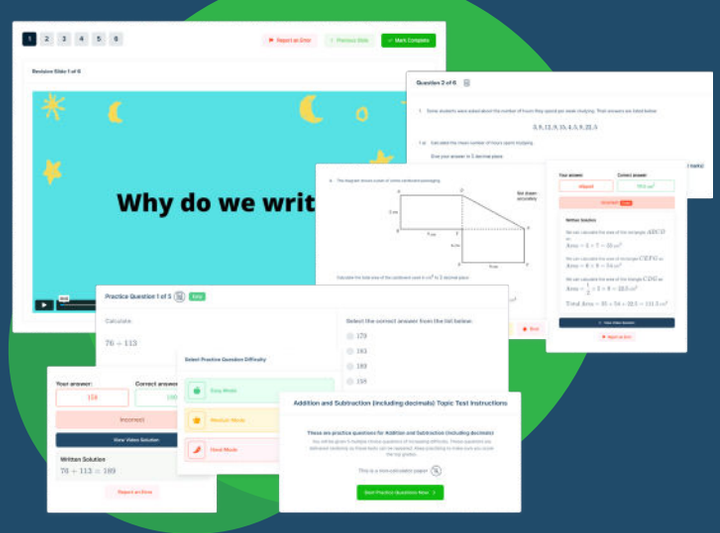

- Explainer videos on every topic
- Quick-fire style mutiple choice questions
- Test your knowledge with exam-style questions
- Written solutions for all questions

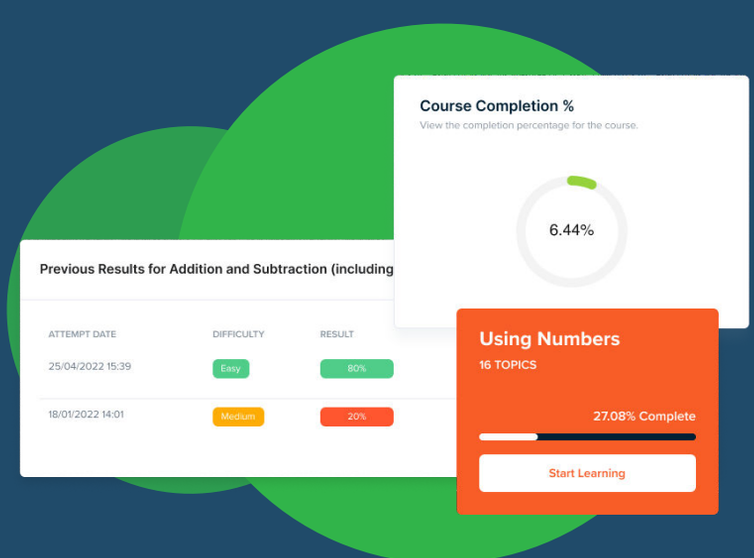

- See your progress through as you progress through each topic area
- Get your average scores for practice questions, topic tests and mock exams
- View all practice question, topic test and mock exam attempts over time
- View historical attempts to analyse your progress over time

Or visit
passfunctionalskills.co.uk

passfunctionalskills.co.uk

You cannot use:

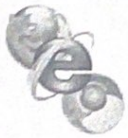

The **Internet**

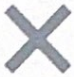

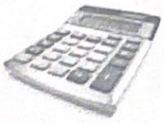

A **calculator**

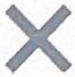

Instructions

1.

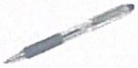

Check your name is correct on Page 1
   Write your **signature** if it is

2.

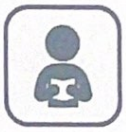

Read each text and question carefully

3.

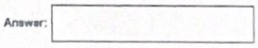

Write your answers in the spaces provided

4.

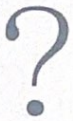

Answer **all** the questions
   Remember to show your **workings**

5.

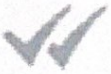

Check your work at the end

6. Ask your teacher for more **paper** if you need it.
   Write your name on any extra pieces of paper.

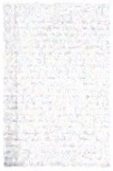

7 Your teacher will **collect** your paper at the end of the assessment

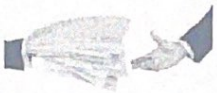

passfunctionalskills.co.uk

Question 1 **(1 mark)**

Put the following numbers in order.

176 63 113 140 128

63	113	128	140	176

Question 2 **(2 marks)**

Divide 86 by 3 and show the **remainder**.

Show your workings.

$$\begin{array}{r} 28 \text{ r } 2 \\ 3\overline{)86} \end{array}$$

86 ÷ 3 = 28 r 2

PASS FUNCTIONAL SKILLS

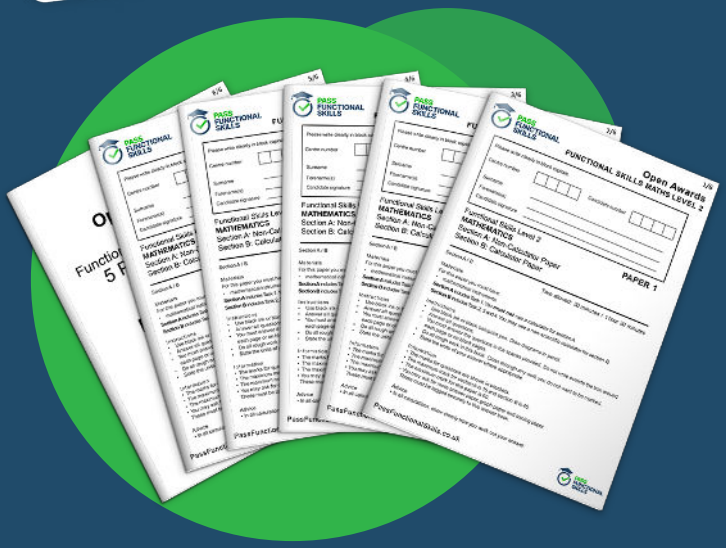

Functional Skills Maths
Level 2 Practice Papers

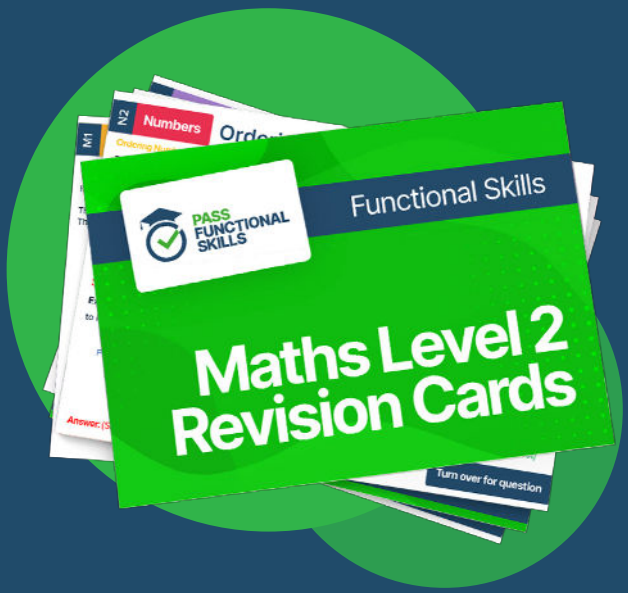

Functional Skills Maths
Level 2 Revision Cards

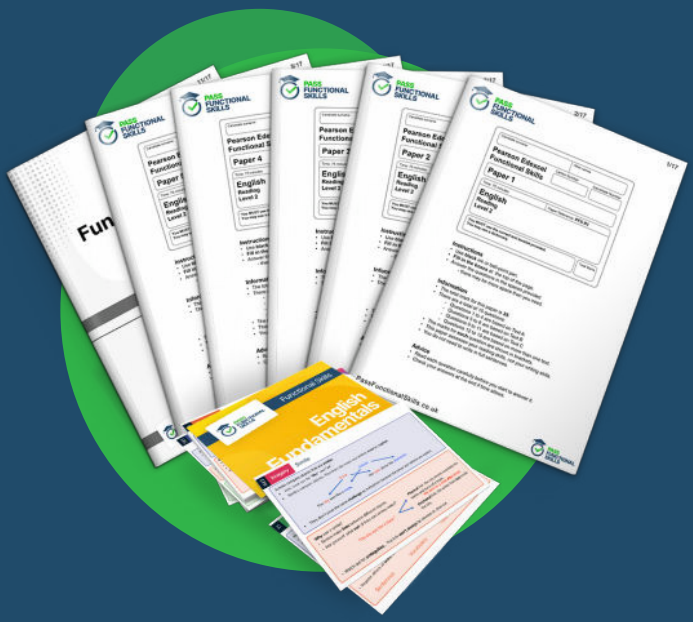

Functional Skills English Level 2
Practice Papers & Revision Cards

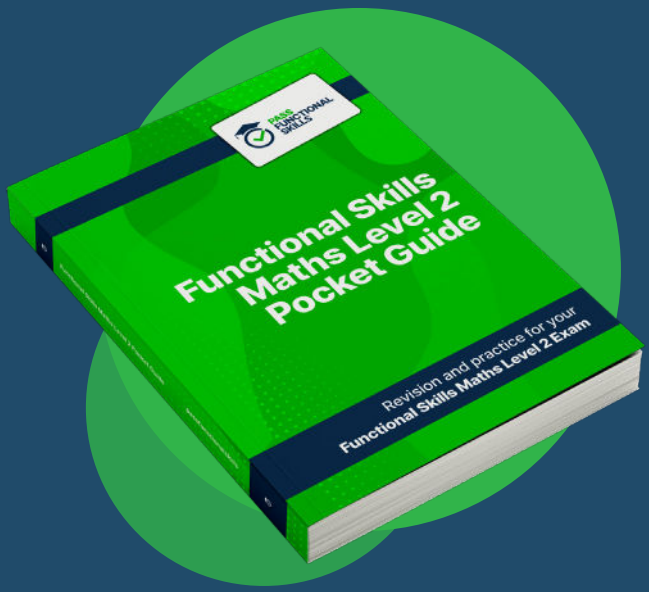

Functional Skills Maths
Level 2 Pocket Revision Guide

Or visit
passfunctionalskills.co.uk

Question 3

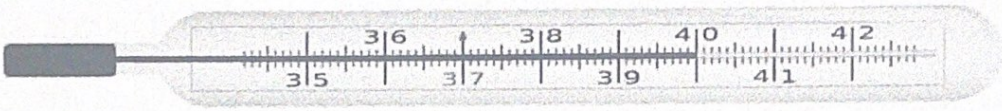

(2 marks)

Ashley is feeling unwell.

Ashley's temperature yesterday was 37 degrees.

The thermometer shows Ashley's temperature today.

How many **degrees higher** is Ashley's temperature today than it was yesterday?

Show your workings.

The temperature on the thermometer shows 40 degrees.

40 − 37 = 3 degrees higher today

passfunctionalskills.co.uk

Question 4 **(2 Marks)**

Monica needs 83 plants to fill a flower bed at the park.

She only has 56 plants.

How many **more** plants does Monica need?

$$\begin{array}{r} \cancel{8}^{7}\,{}^{1}3 \\ -\ 5\ 6 \\ \hline 2\ 7 \end{array}$$

83 − 56 = 27

Monica needs 27 more plants.

End of Part A