PassFunctionalSkills.co.uk

ncfe.

Sample Paper: P000310

NCFE Functional Skills Qualification in Mathematics at Level 1 (501/2325/7)

Time Allowed 2 HOURS

SAMPLE

You **need** the following to complete this assessment:

- ruler
- calculator

Read each document and activity carefully and attempt to answer **all** activities.

Write your answers in the spaces provided and ensure that your writing is legible.

If extra pages are used, please make sure your name is on them and they're securely fastened to this booklet.

At the end of the assessment hand all documents over to the invigilator as instructed.

DO NOT TURN OVER UNTIL YOU ARE INSTRUCTED TO DO SO BY THE INVIGILATOR.

For Examiner use only:

Activity number	1	2	3	Total
Total Marks awarded				
Total Marks available	**14**	**12**	**14**	**40**

Scanned with CamScanner

PASS FUNCTIONAL SKILLS

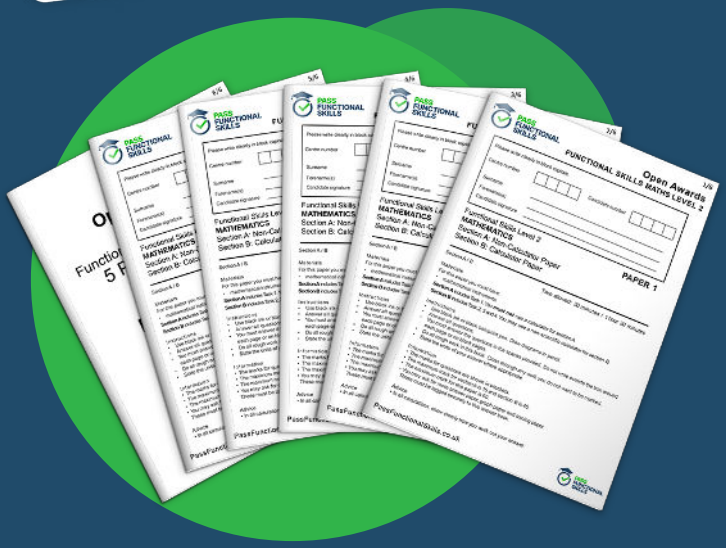

Functional Skills Maths
Level 2 Practice Papers

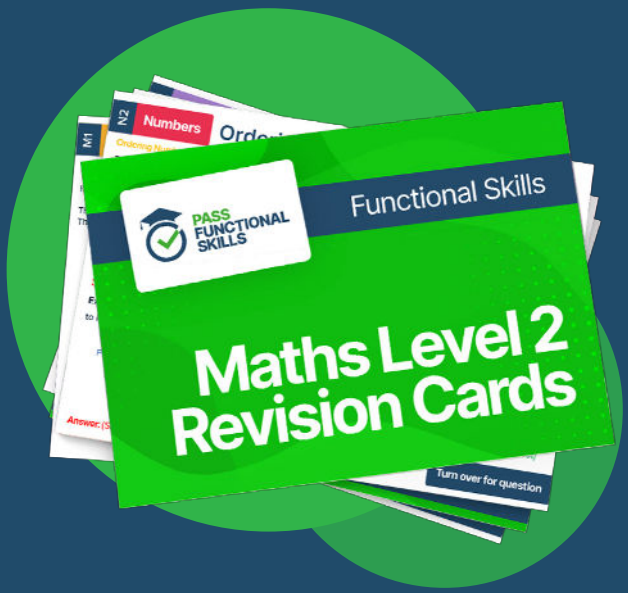

Functional Skills Maths
Level 2 Revision Cards

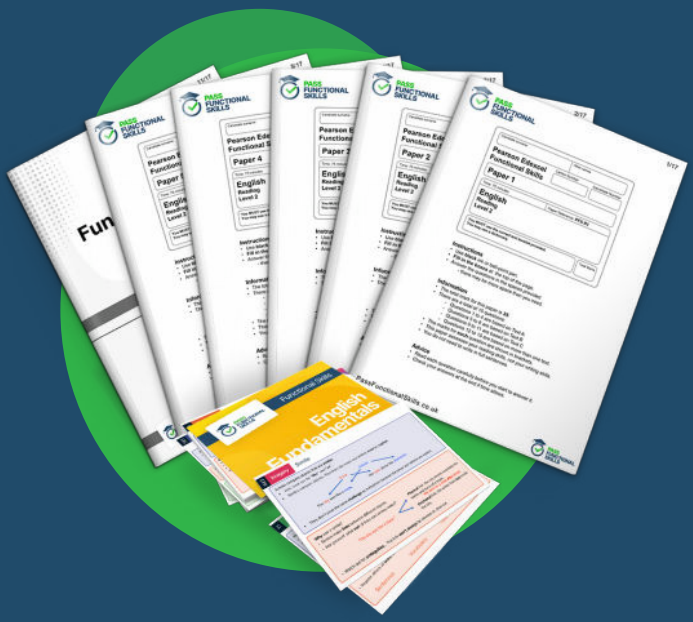

Functional Skills English Level 2
Practice Papers & Revision Cards

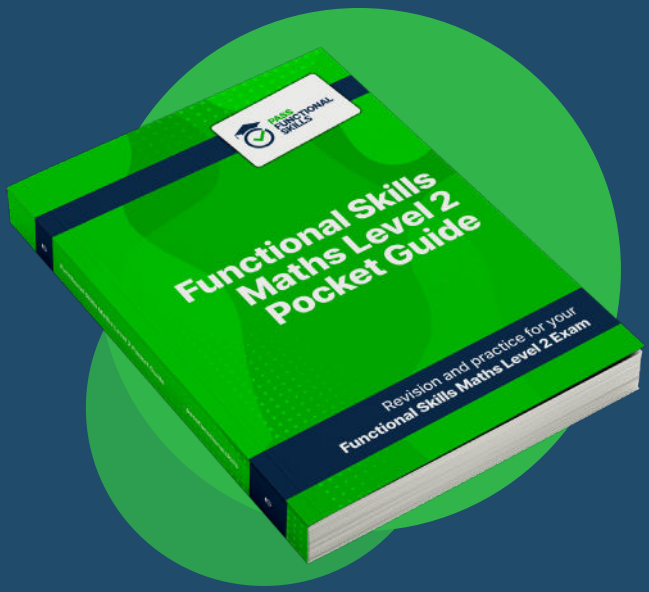

Functional Skills Maths
Level 2 Pocket Revision Guide

Or visit
passfunctionalskills.co.uk

PassFunctionalSkills.co.uk

Fruit Stall

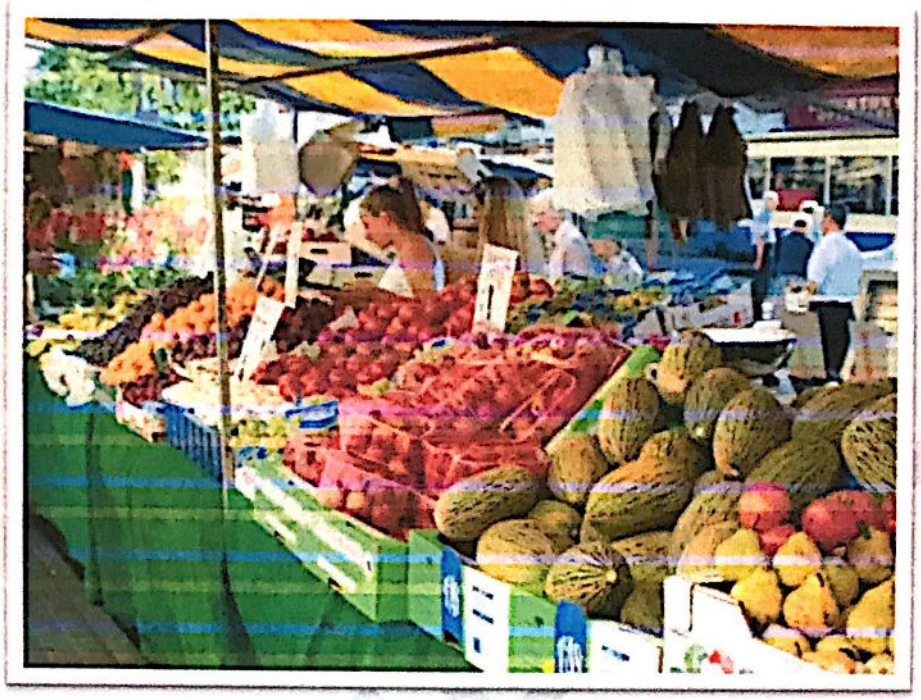

This assessment is about a fruit stall.

Complete activities 1, 2 and 3 based on the documents provided for each activity.

SAMPLE

Scanned with CamScanner

PassFunctionalSkills.co.uk

Activity 1

Task A

1.

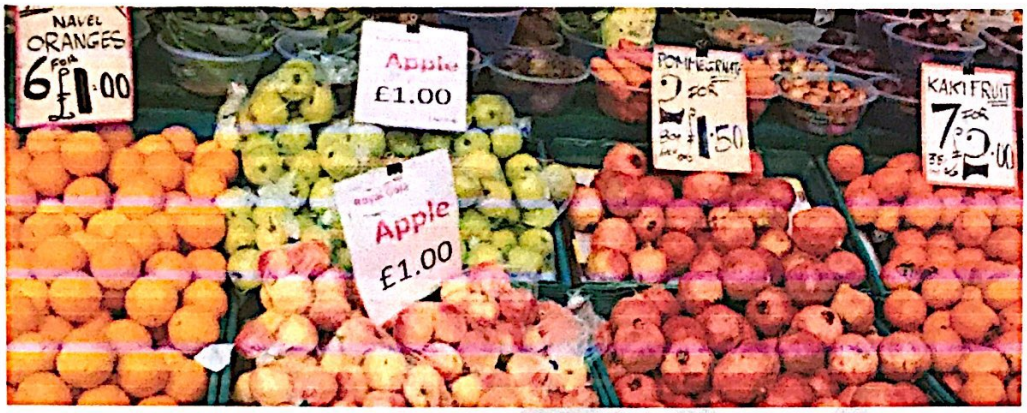

Carmel and Eustachy work on a market stall. The stall sells fruit.

Pomegranates cost 80p each or £1.50 for 2.

How much is saved by buying 2 together?

Marks available: 1

Space for your workings:

80p = £0.80
2 x £0.80 = £1.60
£1.60 - £1.50 = £0.10 = 10p.

Your answer:

10p

Scanned with CamScanner

PassFunctionalSkills.co.uk

2. Kaki fruit cost 35p each. There is a special offer of 7 for £2.

Compare the costs of buying 6 kaki fruit with 7 kaki fruit.

Marks available: 2

You must show your working:

35p = £0.35
£0.35 × 6 = £2.10 for 6
This is 10p more than £2 for 7

Your answer:

7 costs 10p less than 6

3. Navel oranges cost £1 for 6. The price label does not show the price for 1 orange.

Carmel wants the price per orange to be 3p more than when buying 6.

What is the lowest price she should charge for 1 navel orange?
Give your answer **in pence.**

Marks available: 2

You must show your working:

£1 ÷ 6 = £0.1666... = £0.17 rounded up.
£0.17 + 3p = 17p + 3p = 20p.

Your answer:

20p

SAMPLE

Scanned with CamScanner

PassFunctionalSkills.co.uk

Task B

1.

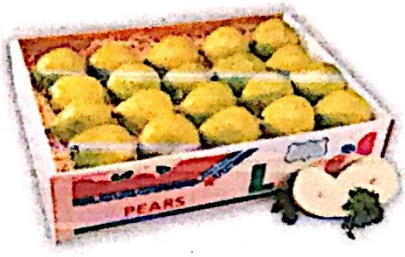

Carmel buys cases of pears and sells them in bags.

This week she bought 20 cases at £9 each.

If she sells a full case she makes a profit of one third of the cost.

If Carmel sells all the pears how much profit would she expect to make?
Give your answer **in pounds.**

Marks available: 2

You must show your working:

20 × £9 = £180 total spend.
Profit = £180 × $\frac{1}{3}$ = £60.

Your answer:

£60

SAMPLE

Scanned with CamScanner

PassFunctionalSkills.co.uk

2. Carmel estimates that pears weigh 150 grams (g) each.
A bag of pears weighs 1.2 kilograms (kg).

How many pears would be in a bag?

Marks available: 3

You must show your working:

1.2 kg = 1200g

No of pears = $\frac{1200}{150}$ = 8 pears

Your answer:

8

Show how you can check your answer:

Check as 8 × 150 = 1200

SAMPLE

Scanned with CamScanner

PassFunctionalSkills.co.uk

Task C

1. Eustachy wants to know about bags of apples.

He enters the number of apples in 10 bags into a table.

Bag 1	Bag 2	Bag 3	Bag 4	Bag 5	Bag 6	Bag 7	Bag 8	Bag 9	Bag 10
8	11	9	9	12	10	8	9	10	7

Number of apples per bag

What is the average (mean) number of apples in a bag?

Marks available: 3

You must show your working:

There are 10 bags.

$$\text{Mean} = \frac{8+11+9+9+12+10+8+9+10+7}{10}$$

$$= \frac{93}{10}$$

$$= 9.3$$

Your answer:

9.3

Show how you can check your answer:

$9.3 \times 10 = 8+11+9+9+12+10+8+9+10+7$

SAMPLE

Scanned with CamScanner

PassFunctionalSkills.co.uk

2. What is the range of numbers of apples in a bag?

Marks available: 1

Space for your workings:

Range = 12 - 7 = 5

Your answer:

5

Total marks available: 14

SAMPLE

Scanned with CamScanner

PassFunctionalSkills.co.uk

Activity 2

Task A

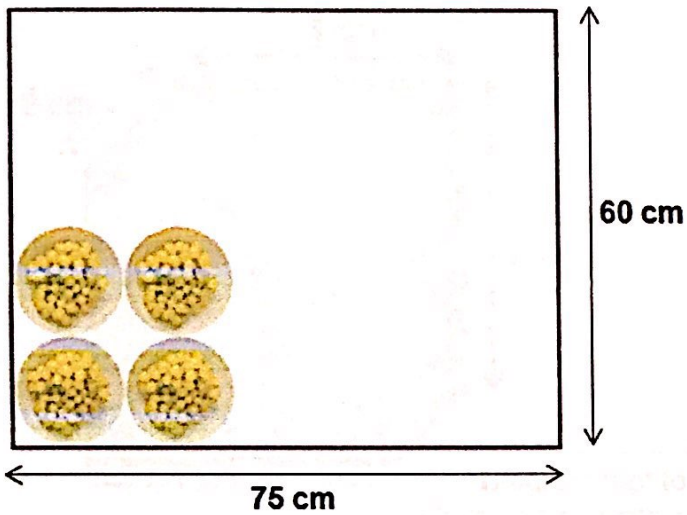

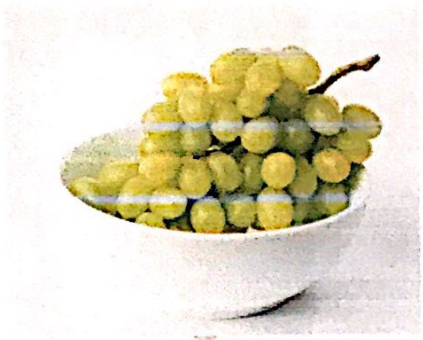

Carmel arranges bowls of grapes on a table in rows, as shown below.
The plan does not show all of the bowls. The table is 75 centimetres (cm) by 60 cm.
The round bowls are 15 cm across.

Plan (not to scale)

How many bowls will fit onto the table?

Marks available: 4

You must show your working:

75 ÷ 15 = 5
60 ÷ 15 = 4
5 × 4 = 20

Your answer:

20

Scanned with CamScanner

PassFunctionalSkills.co.uk

Task B

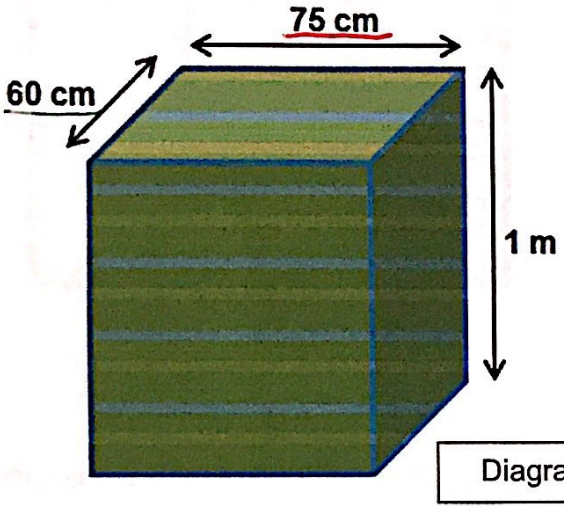

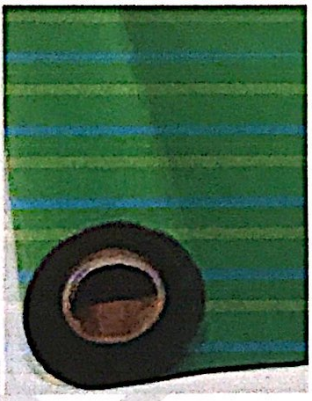

Carmel plans to wrap cloth around all 4 sides of the table and will add a single piece to cover the top of the table.

The cloth is only available with a width of 1 metre (m). It can be bought in any length and costs £3 per metre.

Diagram (not to scale)

What will be the cheapest cost of the cloth?

Marks available: 4

You must show your working:

75cm = 0.75m 60cm = 0.6m

Around the sides = 0.75 + 0.6 + 0.75 + 0.6 = 2.7m.

Need an extra 0.6m for the top.

Total = 3.3m.

3.3 × 3 = £9.90.

Your answer:

£9.90

Scanned with CamScanner

PassFunctionalSkills.co.uk

Task C

1.

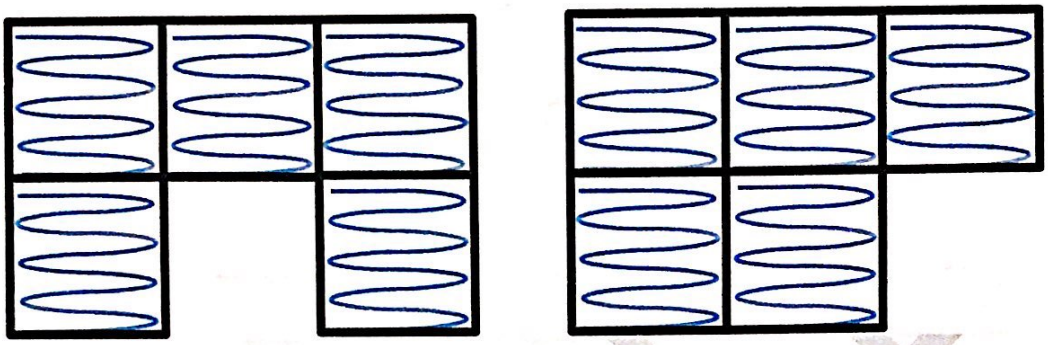

Eustachy is planning a display. He has 5 square tables.

Each table is 1 metre (m) long. Eustachy made 2 plans.

Plan A **Plan B**

What is the total area of the table tops in Plan A?

Marks available: 1

Space for your workings:

Area of 1 table = $1 \times 1 = 1m^2$
There are 5 tables.
Hence, $5m^2$

Your answer:

$5m^2$

SAMPLE

Scanned with CamScanner

PassFunctionalSkills.co.uk

2.

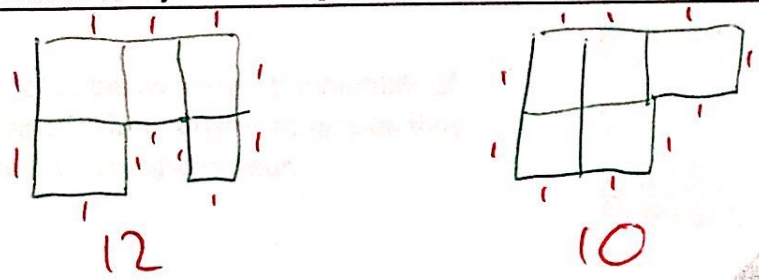

Compare the perimeters of the shapes in Plan A and Plan B.

Marks available: 3

You must show your working:

Your answer:

Plan A has 12m
Plan B has 10m

Total marks available: 12

SAMPLE

Scanned with CamScanner

PassFunctionalSkills.co.uk

Activity 3

Task A

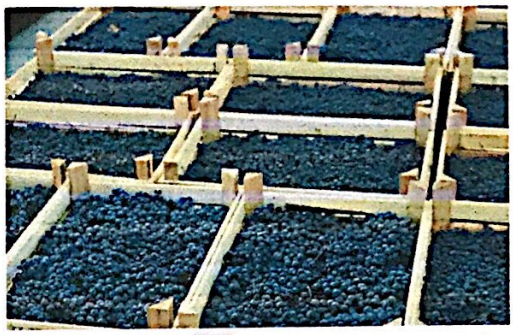

1. Carmel is looking at sales of grapes.

The table below shows the number of cases of different types of grapes they have sold so far this year.

Number of cases of types of grapes

	Colour		
	Green	Red	Black
Seedless	22	8	18
Seeded	3	7	6
Totals	**25**	**15**	**24**

What is the ratio of the number of cases of black seedless grapes to the number of cases of black seeded grapes? Give your answer **in its simplest form**.

Marks available: 2

You must show your working:

18:6 = 3:1

Your answer:

3:1

SAMPLE

Scanned with CamScanner

PassFunctionalSkills.co.uk

2. What percentage of **green** grapes are seeded?

Marks available: 2

You must show your working:

Seeded = 3
Total = 25

$\frac{3}{25} = \frac{12}{100} = 12\%$

Your answer:

12%

SAMPLE

Scanned with CamScanner

PassFunctionalSkills.co.uk

3.

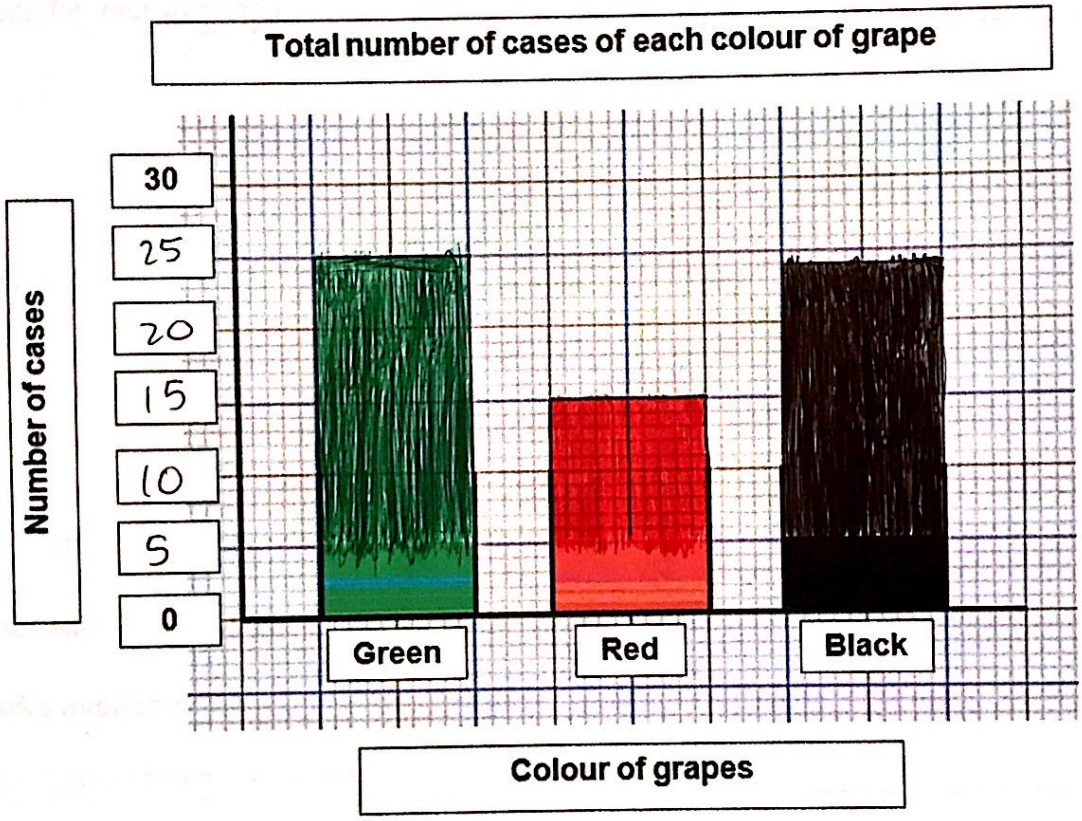

Carmel started to create a bar chart of the total number of cases of each colour of grape.

Complete the bar chart.

Marks available: 3

Your answer:

Scanned with CamScanner

PassFunctionalSkills.co.uk

Task B

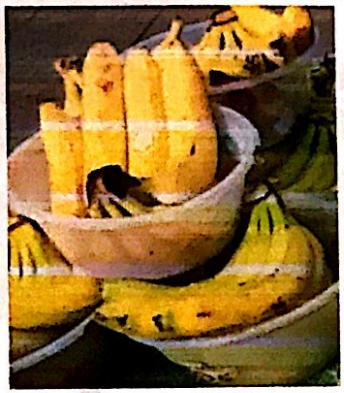

1. The cost of bananas is 80p per kilogram (kg).

The weight of a bunch of bananas is 0.75 kg.

How much would it cost? Give your answer **in pence.**

Marks available: 1

Space for your workings:

80 x 0.75 = 60p

Your answer:

60p

2. The price per kilogram (kg) is going to rise by 15%.

What will be the new price of bananas per kg?

Marks available: 2

You must show your working:

80 x 1.15 = 92p

Your answer:

92p

SAMPLE

Scanned with CamScanner

PassFunctionalSkills.co.uk

Task C

1.

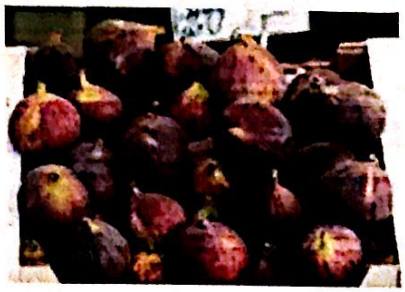

Eustachy checks 80 figs in a box.

4 of the figs are damaged and have to be thrown away.

What is the likelihood of finding a damaged fig?
Give your answer **in its simplest form.**

Marks available: 2

You must show your working:

$\frac{4}{80} = \frac{1}{20}$

Your answer:

$\frac{1}{20}$

SAMPLE

Scanned with CamScanner

PassFunctionalSkills.co.uk

2. Eustachy sold the 76 good figs. Figs sell for 18p each.

How much money did he receive? Give your answer **in pounds.**

Marks available: 2

You must show your working:

76 x 18 = 1368p.
1368p = £13.68

Your answer:

£13.68

Total marks available: 14

End of assessment

SAMPLE

Scanned with CamScanner

FUNCTIONAL SKILLS ONLINE COURSES

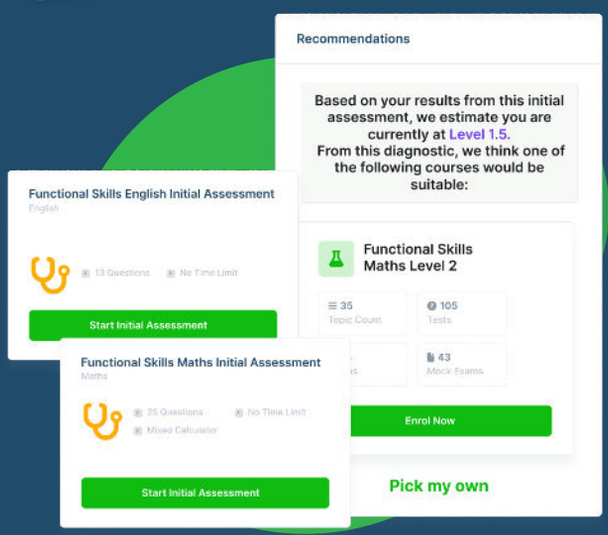

- Your answers are analysed to determine your Current Level
- Suggested courses for you to enrol on based on your calculated level
- Always know the level you are currently working at
- Determine when you are ready to sit your exam

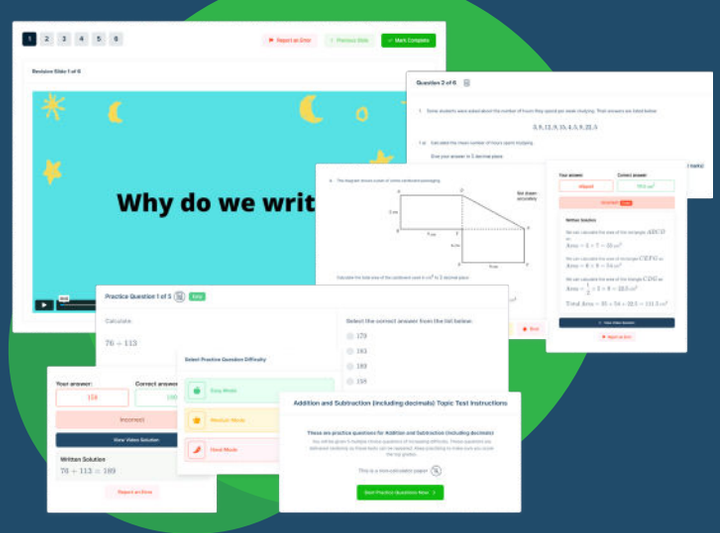

- Explainer videos on every topic
- Quick-fire style mutiple choice questions
- Test your knowledge with exam-style questions
- Written solutions for all questions

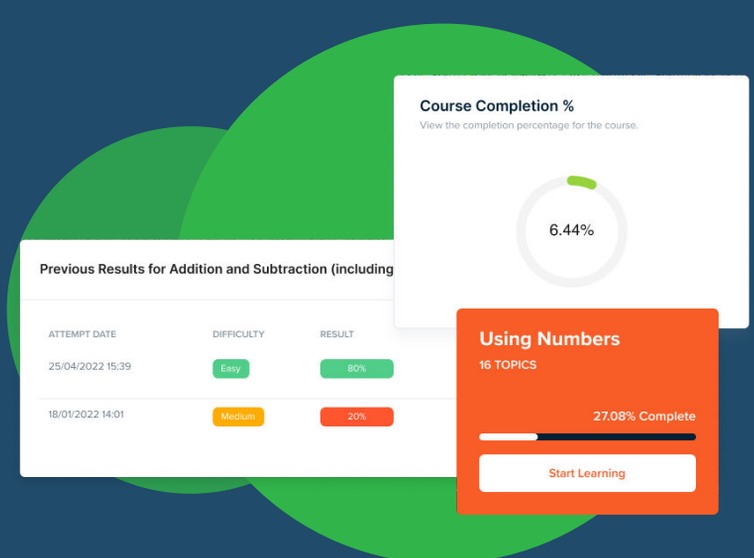

- See your progress through as you progress through each topic area
- Get your average scores for practice questions, topic tests and mock exams
- View all practice question, topic test and mock exam attempts over time
- View historical attempts to analyse your progress over time

Or visit
passfunctionalskills.co.uk