PASS FUNCTIONAL SKILLS

Functional Skills Model Solutions

PassFunctionalSkills.co.uk

Book Functional Skills Exams

See our Functional Skills Course

More Free Revision Materials

Maths Level 2

Maths Level 1

English Level 2

English Level 1

passfunctionalskills.co.uk

ncfe.

NCFE Entry Level 2 Functional Skills Qualification in Mathematics (603/5053/2)

Paper number:	Paper 2
Section A:	Non-calculator Test

Time allowed: 25 minutes

Learner instructions

- Answer **all** questions.
- Read each question carefully.
- Write your answers in the spaces provided.
- Show your working, as marks may be awarded for working.
- This shows you where to write your working and answers.
- State units in your answers, where appropriate.
- Check your work.

Learner information

- The maximum mark for this section is **8**.
- The marks available for **each** question are shown in brackets.

To be completed by the assessor		Mark
A	Activity 1	/ 8

Resources

You will need:

- a pen, with black or blue ink
- a pencil and eraser
- a 30 cm ruler.

Please complete the details below clearly and in BLOCK CAPITALS.

Learner name _____

Centre name _____

Learner number [ ] Centre number [ ]

Do not turn over until the assessor tells you to do so.

All of the material in this publication is © NCFE.

FUNCTIONAL SKILLS ONLINE COURSES

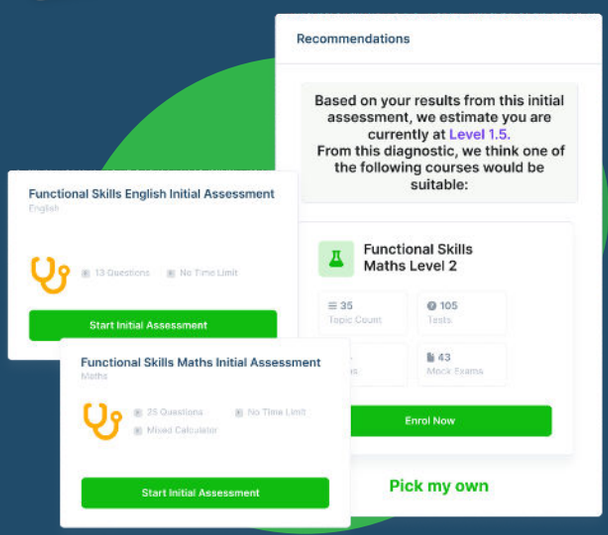

- Your answers are analysed to determine your Current Level
- Suggested courses for you to enrol on based on your calculated level
- Always know the level you are currently working at
- Determine when you are ready to sit your exam

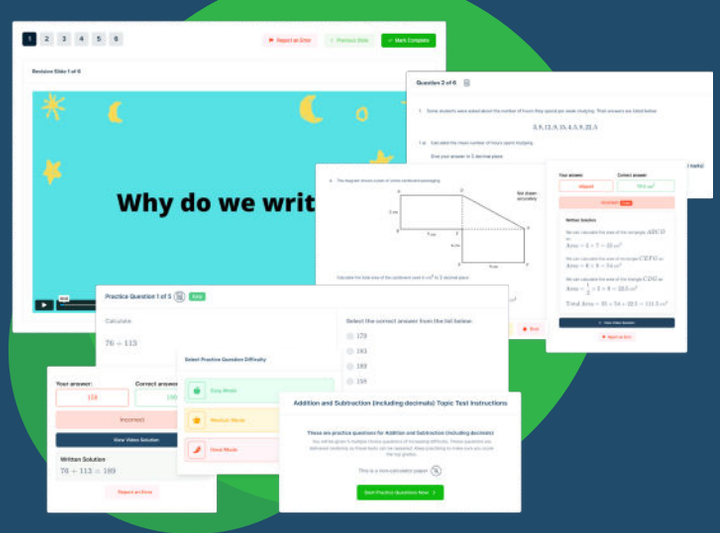

- Explainer videos on every topic
- Quick-fire style mutiple choice questions
- Test your knowledge with exam-style questions
- Written solutions for all questions

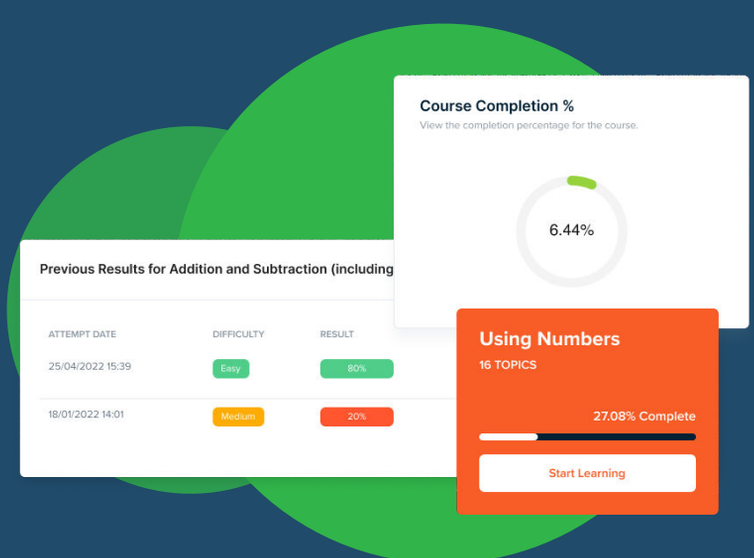

- See your progress through as you progress through each topic area
- Get your average scores for practice questions, topic tests and mock exams
- View all practice question, topic test and mock exam attempts over time
- View historical attempts to analyse your progress over time

Or visit
passfunctionalskills.co.uk

passfunctionalskills.co.uk

Activity 1: Buying garden tools

James has moved house.

His new house has a garden.

1(a) James needs to buy some garden tools.

He has one hundred and fifty pounds to spend.

Write this as a number.

[1 mark]

£150

1(b) James finds some prices for garden tools online.

Tools	Price
Lawn Mower	£80
Strimmer	£35
Spade	£23
Trowel	£7

What is the total cost?

[2 marks]

£80 + £35 + £23 + £7

= £145

passfunctionalskills.co.uk

1(c) Does James have enough money for all of the garden tools?

[1 mark]

Yes

1(d) On Monday James gets an email to confirm the order.

It says that the order will be delivered in 48 hours.

What day does the order arrive?

[2 marks]

48hr = 2days.

Wednesday.

PASS FUNCTIONAL SKILLS

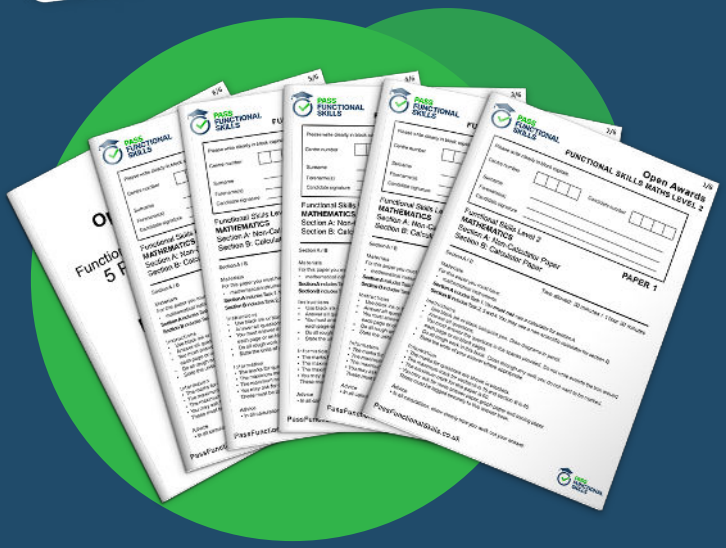

Functional Skills Maths
Level 2 Practice Papers

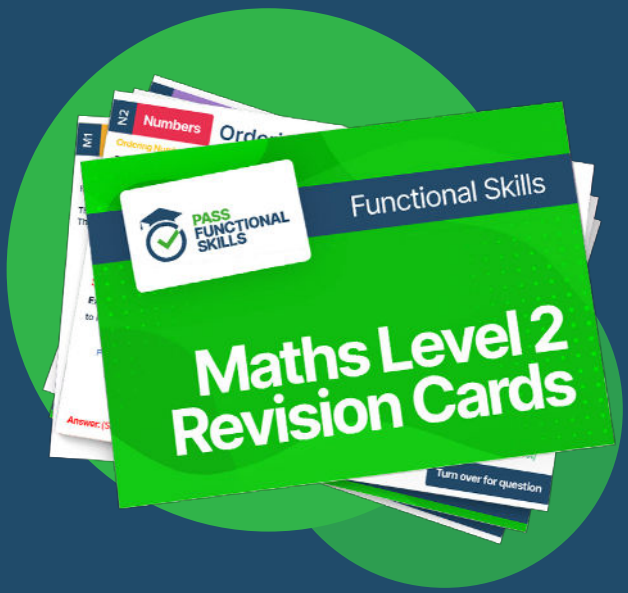

Functional Skills Maths
Level 2 Revision Cards

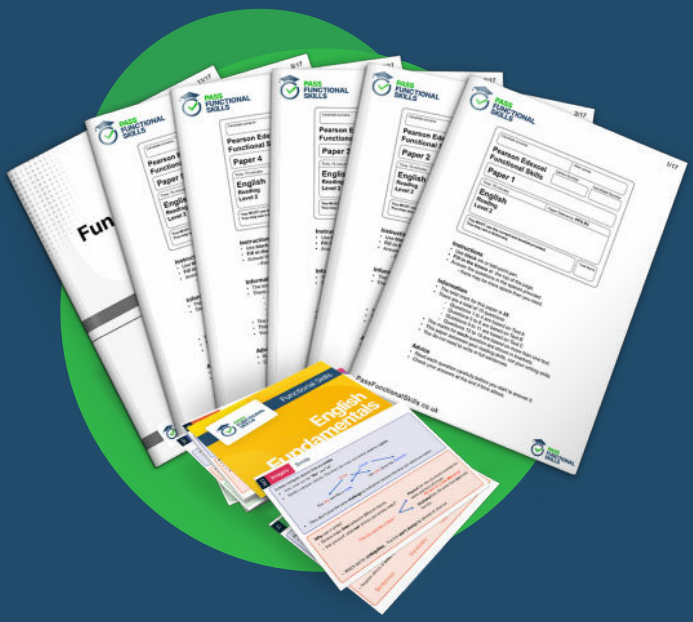

Functional Skills English Level 2
Practice Papers & Revision Cards

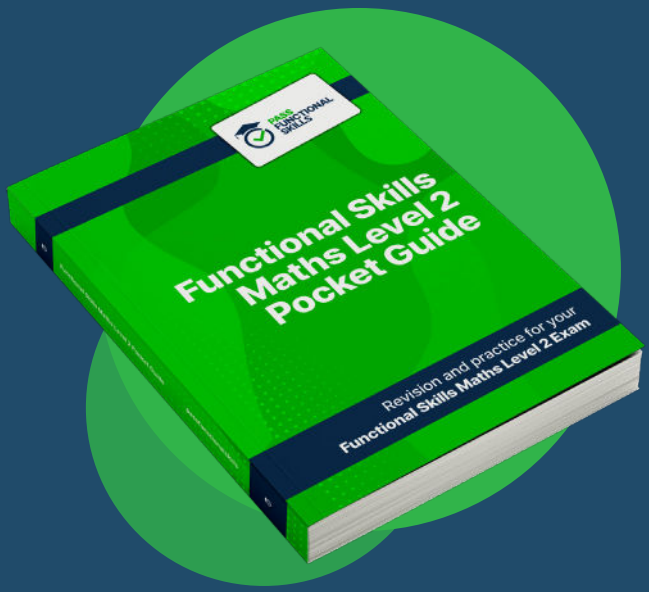

Functional Skills Maths
Level 2 Pocket Revision Guide

Or visit
passfunctionalskills.co.uk

passfunctionalskills.co.uk

1(e) James is sent an update on his delivery.

The order will be delivered at 2 o' clock in the afternoon.

Which clock shows this time?

Tick (✓) your answer.

[1 mark]

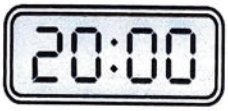

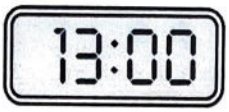

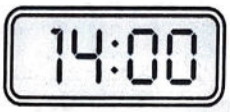

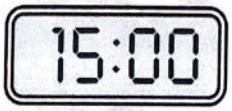

A ( ) **B ( )** **C (✓)** **D ( )**

passfunctionalskills.co.uk

1(f)

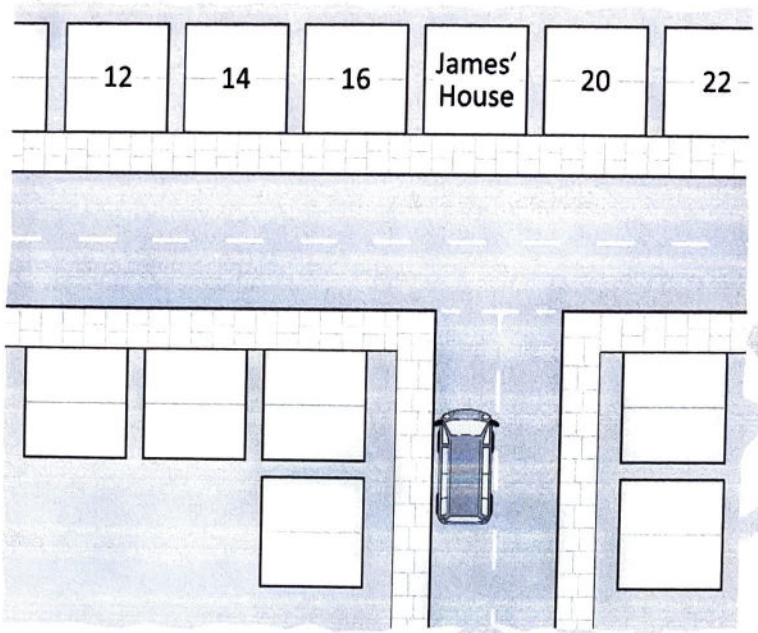

The delivery driver can't find James' house.

He parks the van in the next street.

How can James describe where to go?

[1 mark]

Go forwards.

[Total marks: 8]

This is the end of Section A.