PassFunctionalSkills.co.uk

City & Guilds
A City & Guilds Group Business

SAMPLE PAPER 1
Level 1 Functional Skills Mathematics

Duration: 1 hour 20 minutes
Total marks: 45

SECTION 2 – CALCULATOR PERMITTED

VERSION 1.1

Candidate name (first, last)

First

Last

Candidate enrolment number

Date of birth (DDMMYYYY)

Assessment date (DDMMYYYY)

Centre number

Candidate signature and declaration*

- If you have used any additional answer sheets write the number of additional sheets in this box.
- Please ensure that you **staple** additional answer sheets to the **back** of this booklet, clearly labelling them with your full name, enrolment number, centre number and date in BLOCK CAPITALS.
- You must use a black or blue pen. You may use a pencil for charts and diagrams.

I declare that I had no prior knowledge of the questions in this assessment *and that I will not share information about the questions.

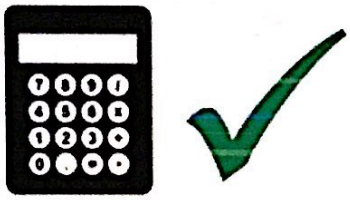

You should have the following for this assessment

- a pen with black or blue ink
- a pencil (for diagrams, graphs and charts only)
- an eraser
- a 30cm ruler
- a protractor.

You may use a calculator for Section 2.

General instructions

- Read through each question carefully.
- Show your working out (where required).
- Write all your working out and answers in this booklet.
- Check your calculations and check that your answers make sense.
- There are additional pages **including graph paper** at the back of this booklet if you run out of space or ask the invigilator if you need additional sheets of paper.

© The City and Guilds of London Institute 2019

Scanned with CamScanner

FUNCTIONAL SKILLS ONLINE COURSES

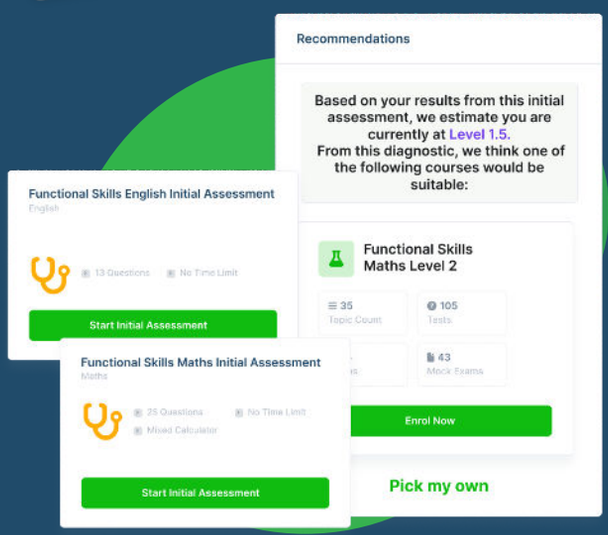

- Your answers are analysed to determine your Current Level
- Suggested courses for you to enrol on based on your calculated level
- Always know the level you are currently working at
- Determine when you are ready to sit your exam

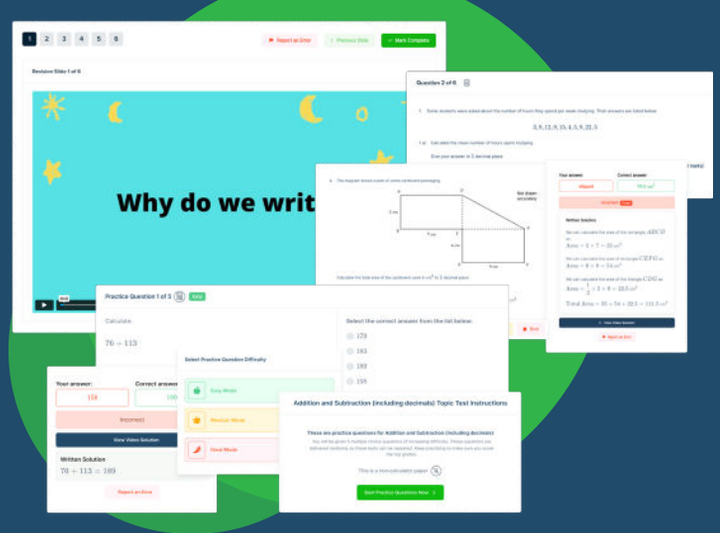

- Explainer videos on every topic
- Quick-fire style mutiple choice questions
- Test your knowledge with exam-style questions
- Written solutions for all questions

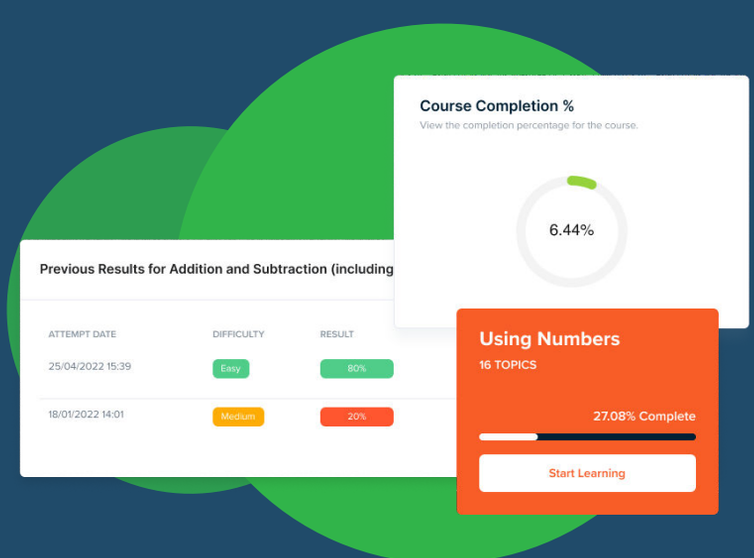

- See your progress through as you progress through each topic area
- Get your average scores for practice questions, topic tests and mock exams
- View all practice question, topic test and mock exam attempts over time
- View historical attempts to analyse your progress over time

Or visit
passfunctionalskills.co.uk

PassFunctionalSkills.co.uk

SECTION 2 – CALCULATOR PERMITTED

There are **45** marks available in this section.

You should check all your work as you go along.

You may use a calculator.

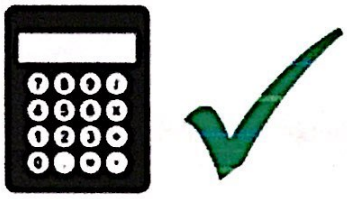

© The City and Guilds of London Institute 2019

Scanned with CamScanner

PassFunctionalSkills.co.uk

Q1

Write **eight hundred and seven thousand, two hundred and five** in figures.

807205

(1 mark)

Q2

What is 2 043.666666 rounded to 2 decimal places?

2043.67

(1 mark)

Q3

Which one of these nets will fold to make a cube?

A

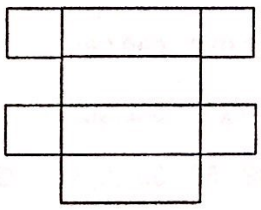

B

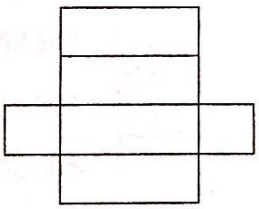

C

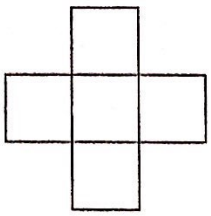

D

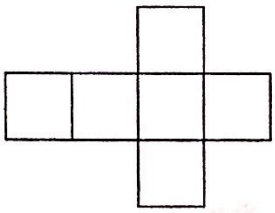

(tick one box)

A ☐ B ☐ C ☐ D ☑

(1 mark)

© The City and Guilds of London Institute 2019

Scanned with CamScanner

PassFunctionalSkills.co.uk

Q4

Which one of these fractions is the **biggest** number?

(tick one box)

- ☐ A $\frac{4}{10}$
- ☑ B $\frac{3}{4}$
- ☐ C $\frac{2}{5}$
- ☐ D $\frac{1}{3}$

(1 mark)

Q5

Which one of the following lists is in decreasing order from the largest to the smallest?

(tick one box)

A	252,080	252,300	250,900	☐
B	252,080	250,900	252,300	☐
C	252,300	252,080	250,900	☑
D	252,300	250,900	252,080	☐

(1 mark)

© The City and Guilds of London Institute 2019

Scanned with CamScanner

PassFunctionalSkills.co.uk

Q6 A customer wants to buy a sofa. The salesperson says he must pay a deposit.

You can pay 10%, that's £39.90
Or you can pay 20%, that's £49.90

Explain why the salesperson must have made a mistake.

Explanation 20% is double 10% but £49.90 is not double £39.90.

(1 mark)

Q7

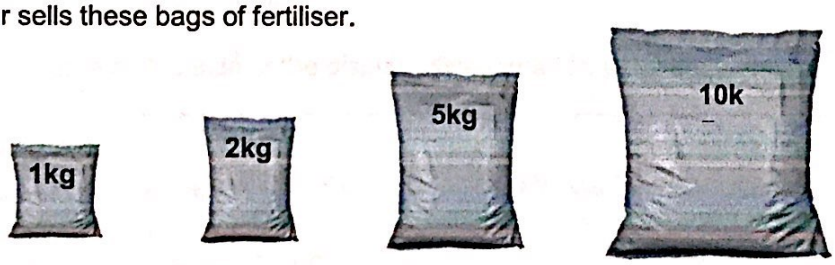

A gardener needs to order fertiliser for a piece of land.
The piece of land is a square with sides measuring 8 metres.

This formula shows how many **grams** of fertiliser she needs.

grams of fertiliser needed = length in metres x width in metres x 25

The supplier sells these bags of fertiliser.

1 kilogram **2 kilograms** **5 kilograms** **10 kilograms**

Which bag of fertiliser should the gardener order? Include figures to explain your answer.

Show all your working.

$8 \times 8 \times 25 = 1600$ g
$= 1.6$ kg
So need 2kg bag

2 **kg bag**

Explanation

(3 marks)

© The City and Guilds of London Institute 2019

Scanned with CamScanner

PassFunctionalSkills.co.uk

Q8

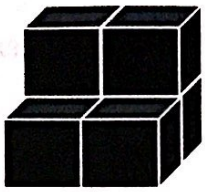

A shelf stacker is making a display in a shop. It is made from six identical boxes. Each box is a cube.

side X

Which one of the shapes below is a side view (elevation) of the display from **side X** ?

Shape A

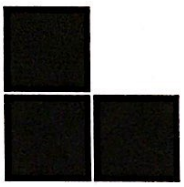

Shape B

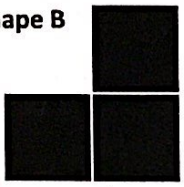

Shape C

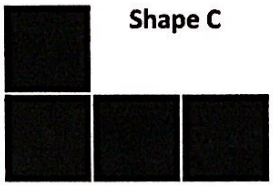

Shape D

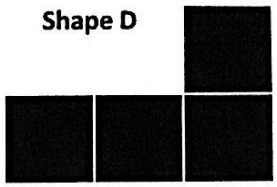

Shape E

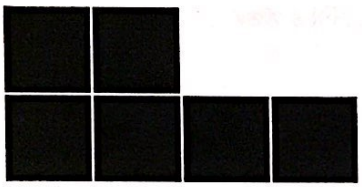

Shape F

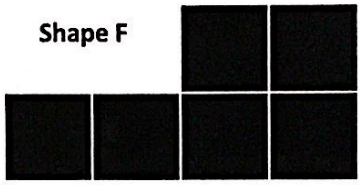

The side view (elevation) from side X is **Shape** B

Each box has sides measuring **0.5m**

Work out the area of this side of the display. **Give units in your answer.**

Show all your working.

Each square is $0.5 \times 0.5 = 0.25$ cm^2.
3 squares
$3 \times 0.25 = 0.75$ cm^2

Area 0.75

Each box weighs 950g

What is the weight of the whole display in **kilograms**?

Show all your working. 6 boxes
$950 \times 6 = 5700$g
$= 5.7$kg

5.7 **kg**

(4 marks)

© The City and Guilds of London Institute 2019

Scanned with CamScanner

PassFunctionalSkills.co.uk

Q9

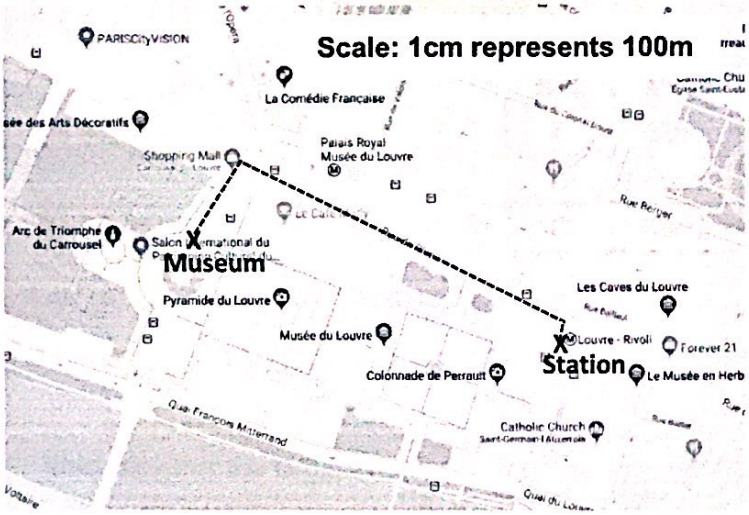

A tourist wants to know how long it will take to walk to a museum.
This map shows the route from a nearby station to the museum.

The route measures 6.5cm on the map.

It takes the tourist 10 minutes to walk a kilometre.

How long will it take him to walk to the museum from the station?
Give units in your answer.

Show all your working.

$6.5 \times 100 = 650m.$
$= 0.65 km.$
$10 \times 0.65 = 6.5$ mins $= 6$ mins 30 secs

Amount of time to walk 6' 30"

(4 marks)

© The City and Guilds of London Institute 2019

Scanned with CamScanner

PassFunctionalSkills.co.uk

Q10

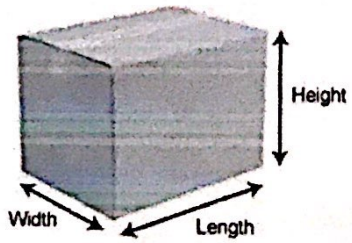

A sales rep needs some cardboard boxes to store samples at work.

The office supplier has three different sized boxes.

Box	Width	Length	Height
A	35cm	35cm	55cm
B	40cm	40cm	40cm
C	30cm	60cm	30cm

Which box has the largest volume?

Explain your answer. Include figures to support your explanation.

Answer A

Show all your working.

$35 \times 35 \times 55 = 67375 cm^3$

$40 \times 40 \times 40 = 64000 cm^3$

$30 \times 60 \times 30 = 54000 cm^3$

A is biggest.

Explanation

(4 marks)

© The City and Guilds of London Institute 2019

Scanned with CamScanner

PassFunctionalSkills.co.uk

Q11

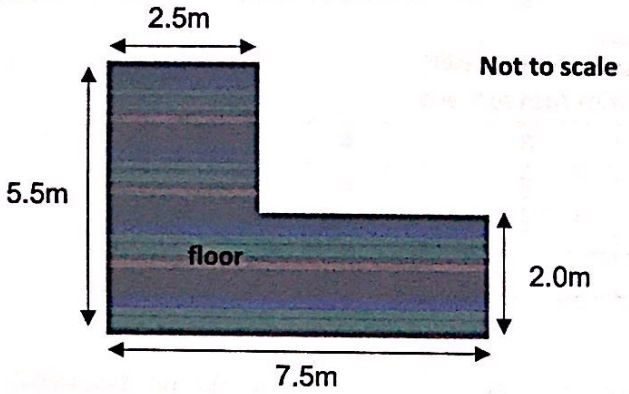

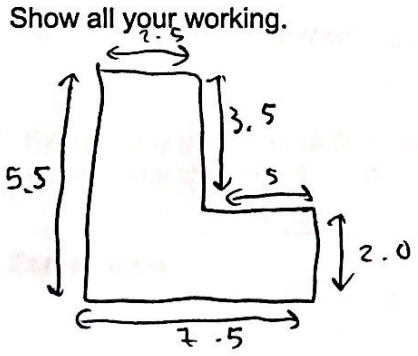

A carpet fitter needs to order some fixing strips to hold the carpet all around the edges of this floor.

He can cut and join fixing strips.

An online shop has packs of fixing strips on offer

Carpet Supplies Direct

Fixing strips: 6-metre packs
£7.99 per pack

*** Buy one get one free ***

Work out the total cost for the packs of fixing strips the carpet fitter needs to order.

Show all your working.

2.5 + 3.5 + 5 + 2.0 + 5.5 + 7.5

= 26 m.

26 ÷ 6 = 4 $\frac{2}{3}$ so need 5 packs.

BOGOF so 2 packs free

Pay for 3 packs.

3 × £7.99 = £23.97

Total cost £ 23.97

(5 marks)

© The City and Guilds of London Institute 2019

Scanned with CamScanner

PassFunctionalSkills.co.uk

Q12 A doctors' receptionist wants to display a notice to show patients how long, on average, they will wait to see a doctor.

The receptionist recorded how long past their appointment time patients at the surgery waited to see their doctor yesterday morning.

Minutes waiting (to the nearest minute)		
4	8	6
4	5	3
10	7	5
9	7	4

Complete the notice.

Show all your working.

12 values.

$$\text{Mean} = \frac{4+4+10+9+8+5+7+7+6+3+5+4}{12}$$

$$= \frac{72}{12}$$

$= 6$ minutes.

Hilltop Surgery

Average waiting time

You should expect to wait 6 **minutes to see a doctor today.**

Explain why using the waiting times for yesterday morning might not give a suitable waiting time to put on the notice.

Explanation Yesterday might not have been a normal day.

(3 marks)

© The City and Guilds of London Institute 2019

Scanned with CamScanner

PassFunctionalSkills.co.uk

Q13 A customer needs to buy a washing machine. He wants to pay monthly.

Two different shops have the washing machine he wants.

BROWNS

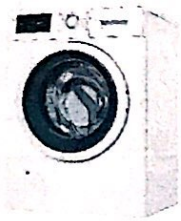

Price £470

Pay monthly offer:
Interest is 15% of the price.
Pay the total amount in 10 equal monthly instalments. First instalment must be paid today.

HS
Home Superstore

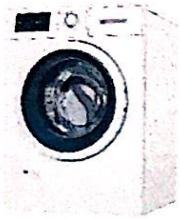

Price £525

Pay monthly offer:
Interest is 5% of the price.
Pay 1/3 today and the rest in 4 equal monthly payments.

Work out which offer is cheaper and by how much. How much would the customer need to pay today?

Show all your working.

£470 x1.15 = £540.50

£ 525x1.05 = £551.25

£551.25 - £540.50 = £10.75

10 installments of £54.05

Shop Browns **offer is cheaper by £** 10.75

Amount to pay today £ 54.05

(5 marks)

© The City and Guilds of London Institute 2019

Scanned with CamScanner

PassFunctionalSkills.co.uk

Q14

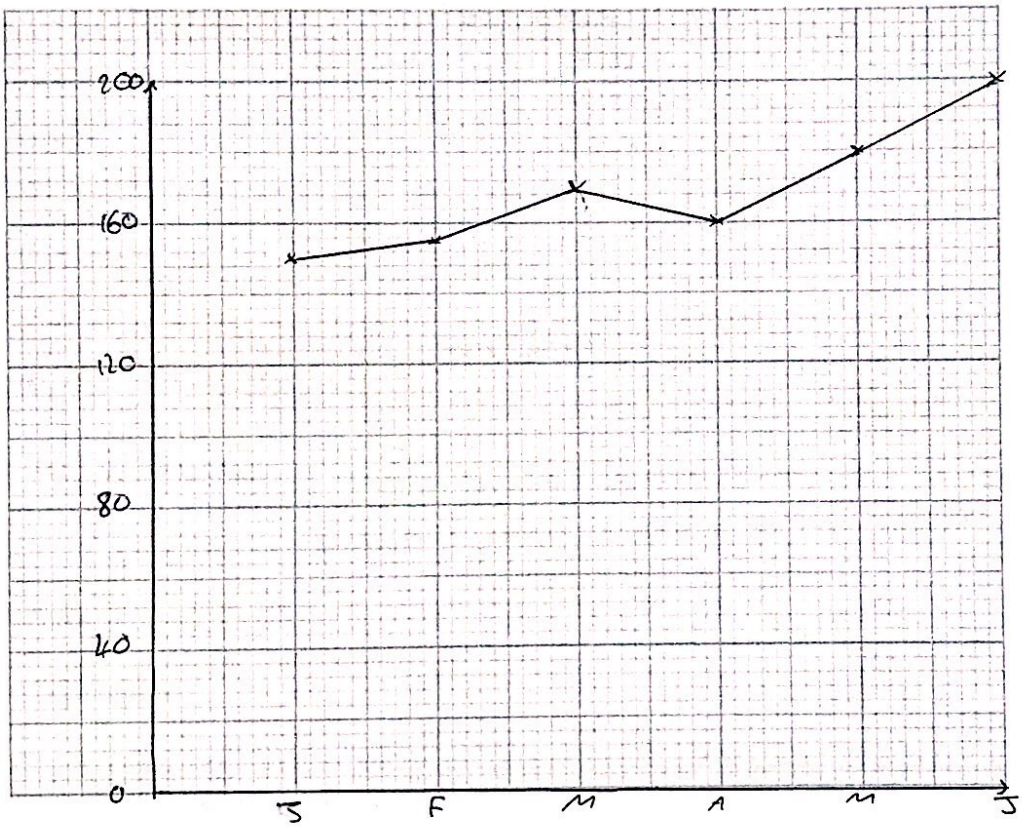

This table shows the number of orders a sales person got in six months.

Month	Number of orders
January	150
February	155
March	170
April	160
May	180
June	200

Draw a line graph to show this information.

Explain what your graph shows about the number of orders.

Explanation The number of orders was lowest in January and highest in June.

(5 marks)

© The City and Guilds of London Institute 2019

Scanned with CamScanner

PassFunctionalSkills.co.uk

Q15 Your boss needs to go to a meeting in London on Sunday.
He lives half an hour drive from Stockport station.
He doesn't want to leave home too early.

The meeting starts at 14:00. It is in a hotel a 15-minute walk from the station in London.

This is the train timetable for Sunday.

Sundays						
Manchester	0920	1020	1035	1115	1135	1155
Stockport	0928	1029	1046	1124	1144	1205
Stoke-on-Trent	1000	1100	1115	1152	1214	1235
London	1206	1254	1257	1328	1347	1410

The website also has information about ticket prices.

Prices between Stockport and London		
Ticket type	**Off-peak (weekends)**	**Peak (any day)**
Single (one way)	£44.55	£175.00
Return (two journeys)	£89.10	£242.00

Work out the best train for your boss to catch.
Explain why you chose that train.

Show your working. 1124 from Stockport is latest train that gets into London on time.

Train 1124

Explanation

Your boss will travel back on Monday

Work out the cheapest cost for your boss to travel to London and back.

Show your working. Single both days:
£44.55 + £175.00 = £219.55

Cheapest cost £ 219.55

(6 marks)

End of Section 2

© The City and Guilds of London Institute 2019

Scanned with CamScanner

PASS FUNCTIONAL SKILLS

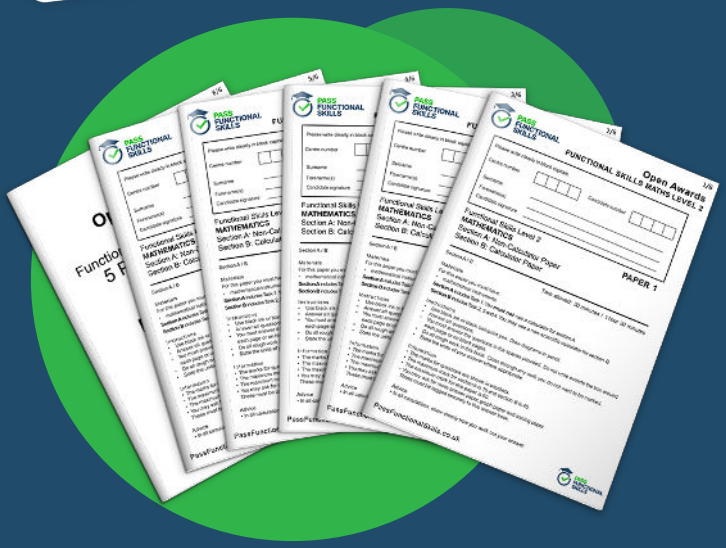

Functional Skills Maths
Level 2 Practice Papers

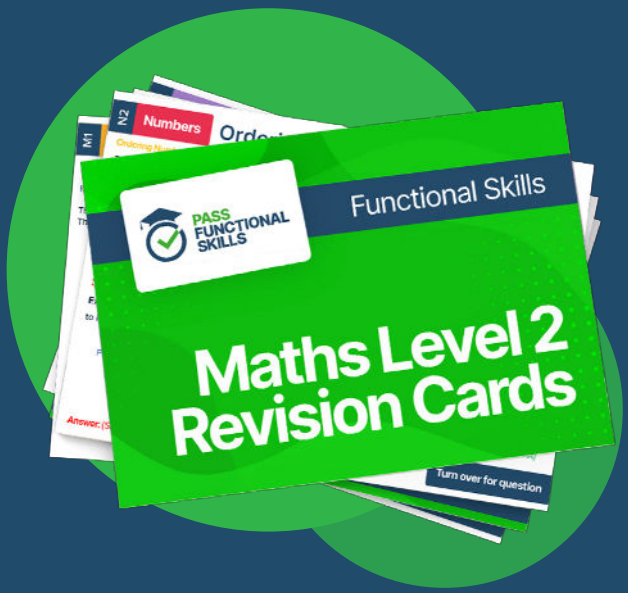

Functional Skills Maths
Level 2 Revision Cards

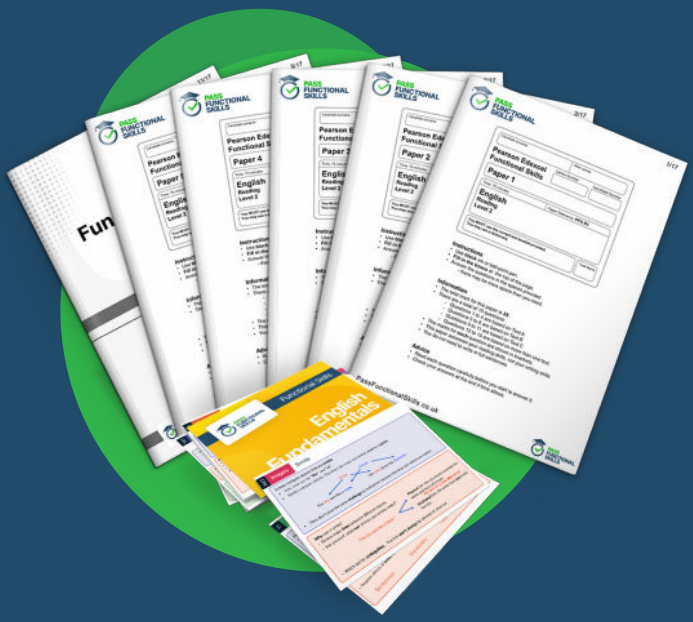

Functional Skills English Level 2
Practice Papers & Revision Cards

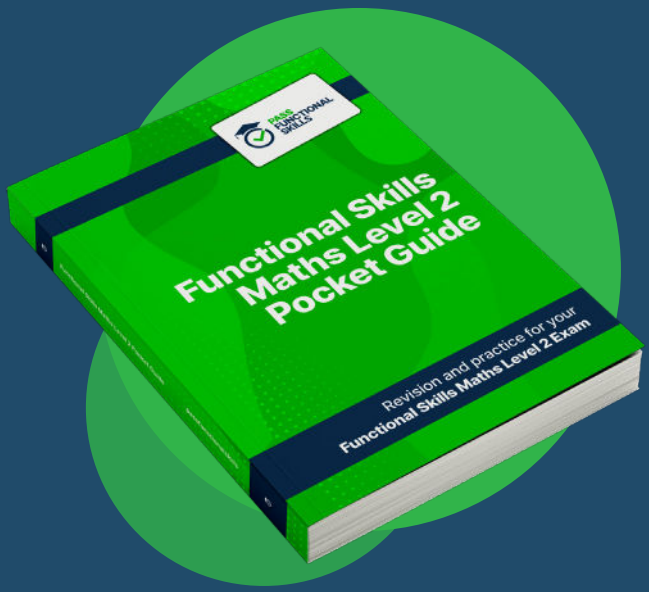

Functional Skills Maths
Level 2 Pocket Revision Guide

Or visit
passfunctionalskills.co.uk