PASS FUNCTIONAL SKILLS

Functional Skills Model Solutions

PassFunctionalSkills.co.uk

Book Functional Skills Exams

See our Functional Skills Course

More Free Revision Materials

Maths Level 2

Maths Level 1

English Level 2

English Level 1

passfunctionalskills.co.uk

Functional Skills Mathematics (4748) Entry 1 Sample Assessment

www.cityandguilds.com
March 2020
Version 1.2

Candidate's paper – Calculator allowed

Craft Shop

Time allowed – 65 minutes

Marks: 24

Name: _____

City & Guilds Enrolment Number: _____

Date of registration: _____

Date of assessment: _____

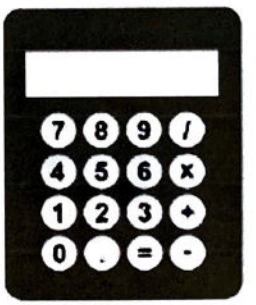

You will need

- a calculator
- a pen with black or blue ink
- a pencil
- a rubber
- a ruler.

You may use a dictionary.

Instructions

- Read each question carefully.
- Answer **all** the questions.

Candidate's declaration:

I confirm that this assessment is my own work.

Candidate's signature _____

Date _____

passfunctionalskills.co.uk

Calculator paper

There are **24** marks available.

You may use a calculator.

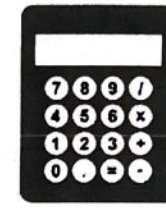

PASS FUNCTIONAL SKILLS

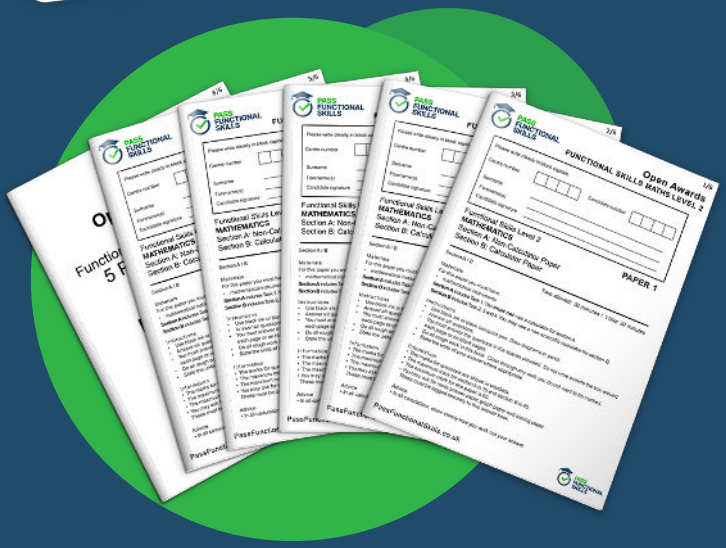

Functional Skills Maths
Level 2 Practice Papers

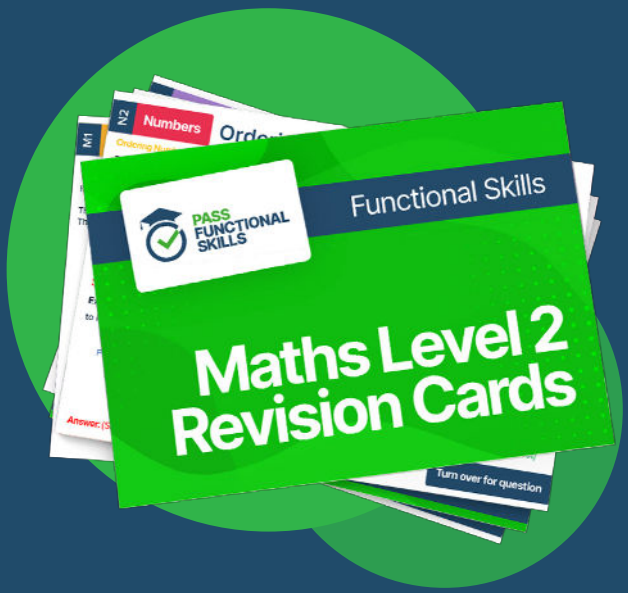

Functional Skills Maths
Level 2 Revision Cards

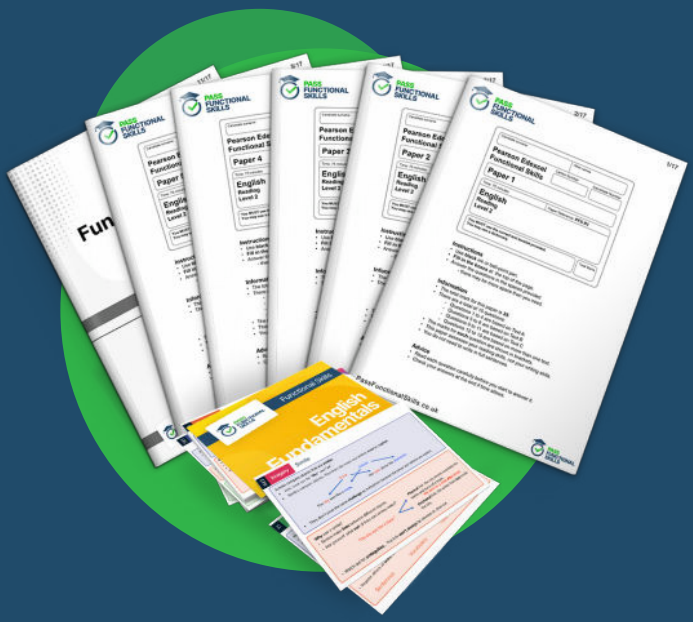

Functional Skills English Level 2
Practice Papers & Revision Cards

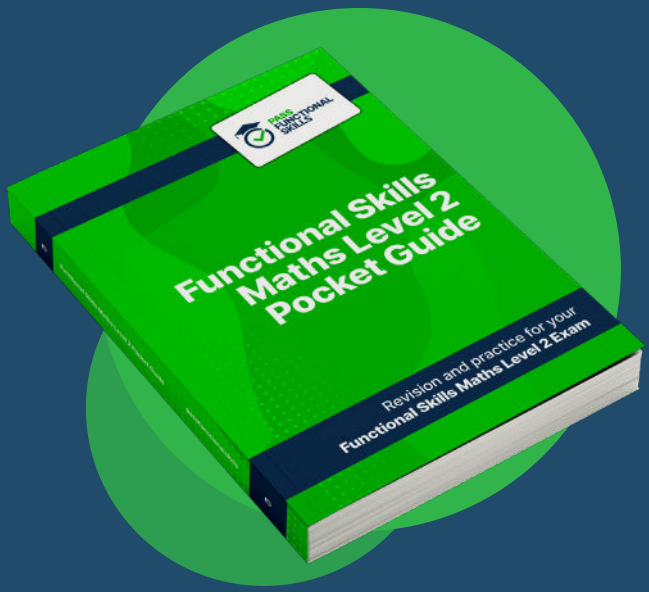

Functional Skills Maths
Level 2 Pocket Revision Guide

Or visit
passfunctionalskills.co.uk

Q1

Write the seasons of the year in order.
Start with **spring**.

Spring.... Summer.. Autumn.. Winter...

1 mark

Q2

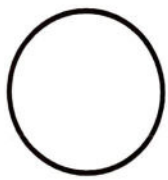

What is the name of this shape?

Circle

1 mark

Q3

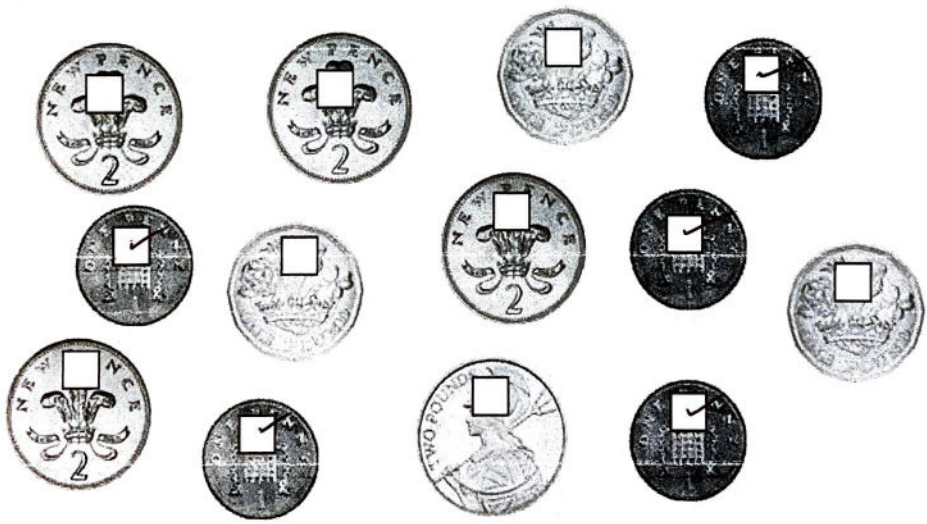

Tick all the 1p coins.

1 mark

passfunctionalskills.co.uk

Q4 A man visits a craft shop.

This is the sign on the door.

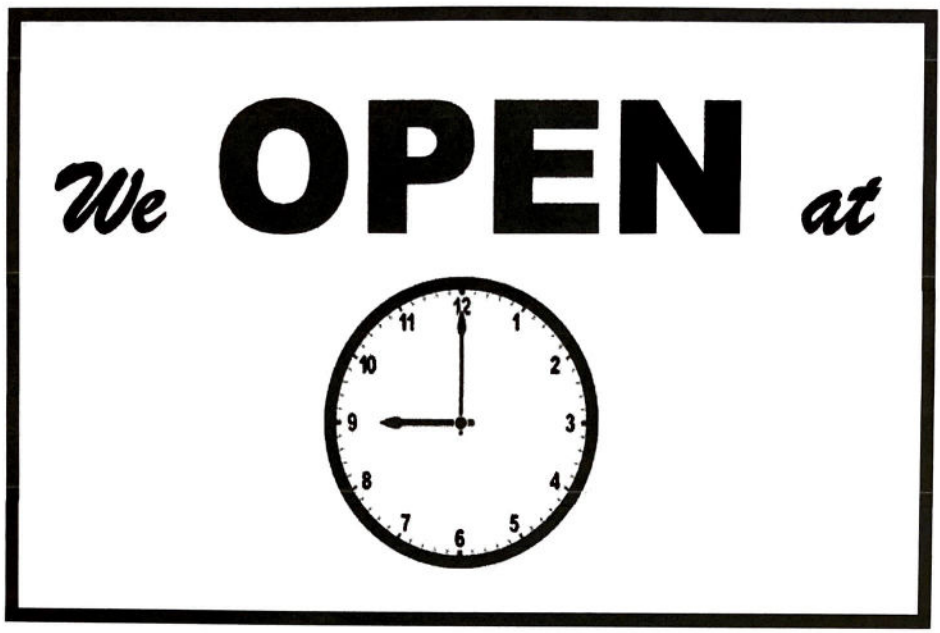

The man checks the time on his watch.

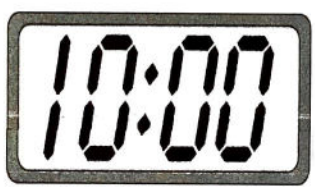

a Is the shop open now?
How do you know?

Yes/No.....Yes.....

I know because

The shop opens at 9:00.
10:00 is later than 9:00.

2 marks

passfunctionalskills.co.uk

b The shop assistant tells the man the craft shop does not open on Sunday and Monday.

How many days of the week is the shop open?

....5..... days

1 mark

Q5

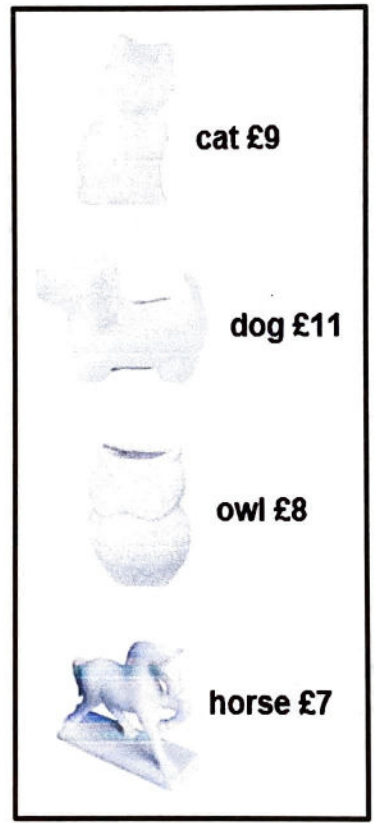

The craft shop sells these model animals.

A man wants to buy an owl.

This is the price list.

a What does the man need to pay?

£.....8.....

1 mark

passfunctionalskills.co.uk

The man has these coins.

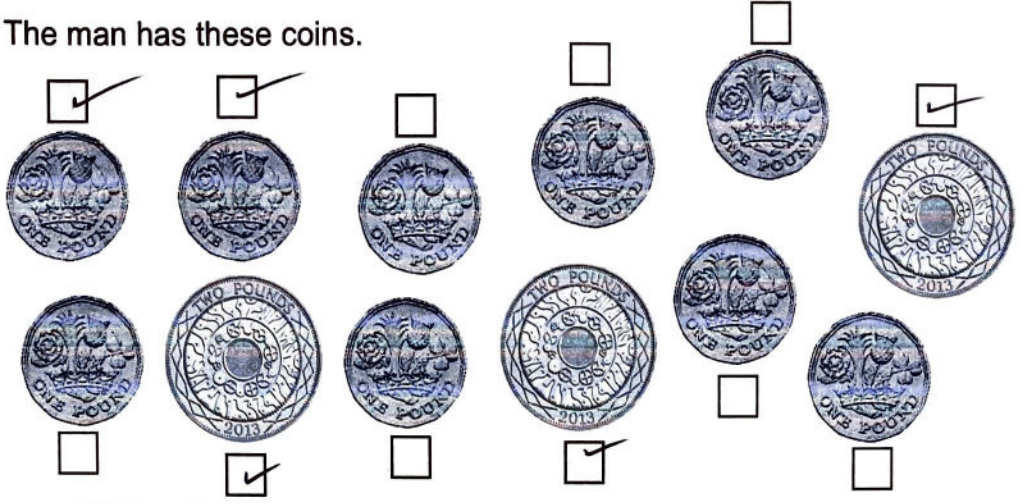

b Which coins will he use to pay for the owl?
Tick them.

1 mark

The assistant looks for a model owl.

This is the display in the craft shop.

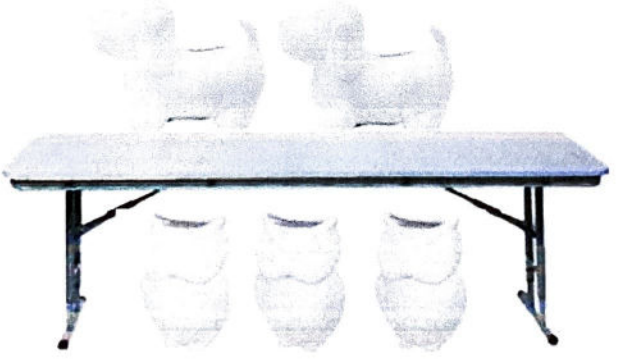

c Use the picture of the display to finish this sentence.

The owls are .....under.....the table.

1 mark

passfunctionalskills.co.uk

The manager wants a chart to show the number of model animals sold last week.

The shop sold 13 horses last week.

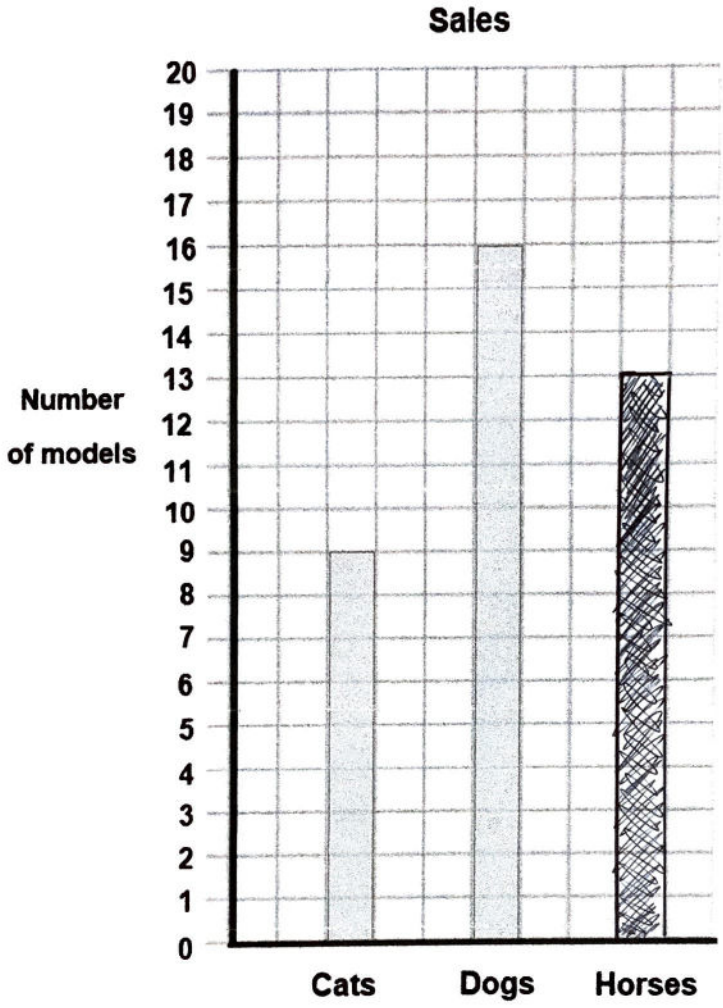

d Draw in the bar for **horses**. **1 mark**

e Explain what your chart shows about the numbers of models sold.

Dogs sold the most, cats sold the least.

1 mark

passfunctionalskills.co.uk

6

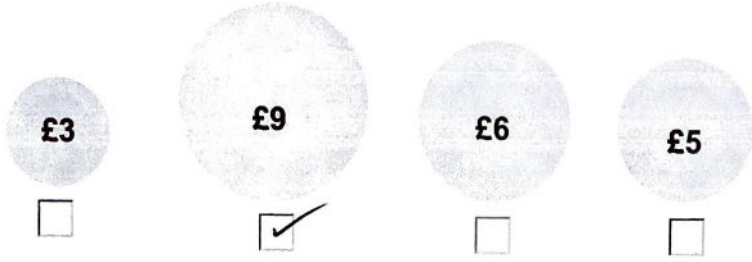

A customer wants to buy a plate to paint.
She wants to paint the biggest plate.

She sees these plates.

a Tick which plate she will buy.

1 mark

The woman pays with this note.

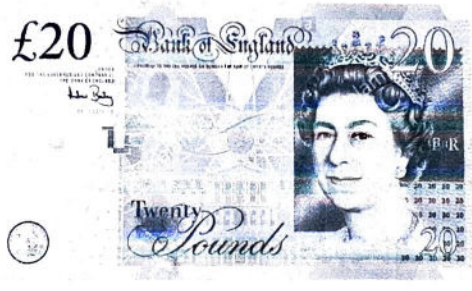

b What change will she get? **Put units on your answer.**

Show your working out

£20 - £9 =

Change £11

3 marks

FUNCTIONAL SKILLS ONLINE COURSES

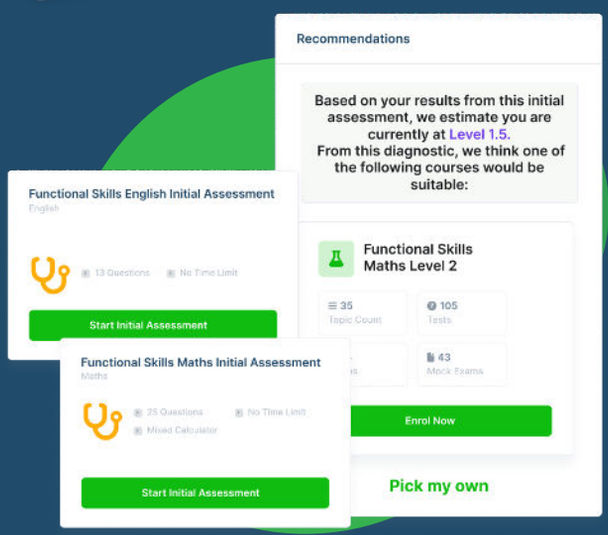

- Your answers are analysed to determine your Current Level
- Suggested courses for you to enrol on based on your calculated level
- Always know the level you are currently working at
- Determine when you are ready to sit your exam

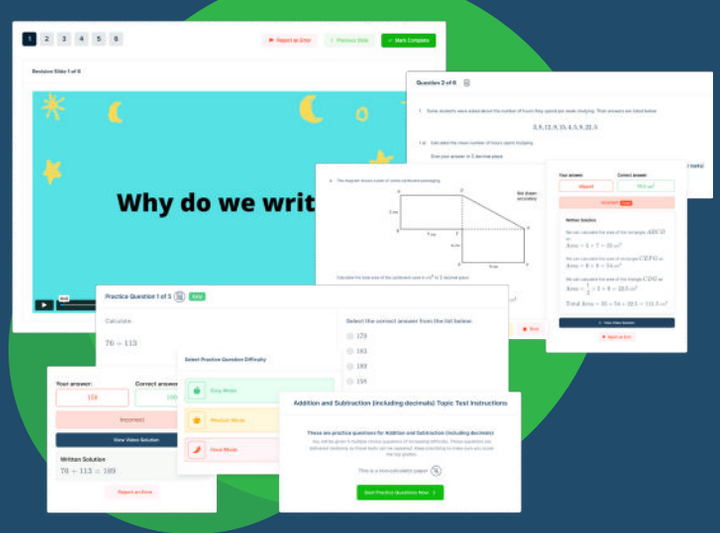

- Explainer videos on every topic
- Quick-fire style mutiple choice questions
- Test your knowledge with exam-style questions
- Written solutions for all questions

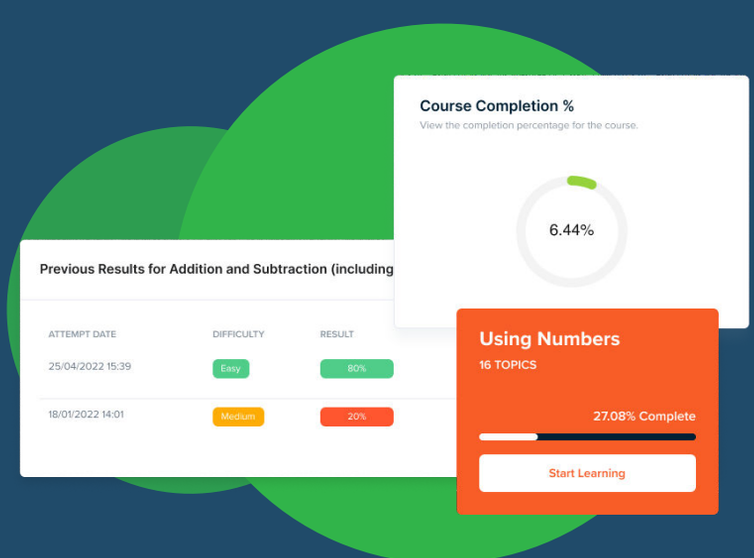

- See your progress through as you progress through each topic area
- Get your average scores for practice questions, topic tests and mock exams
- View all practice question, topic test and mock exam attempts over time
- View historical attempts to analyse your progress over time

Or visit
passfunctionalskills.co.uk

passfunctionalskills.co.uk

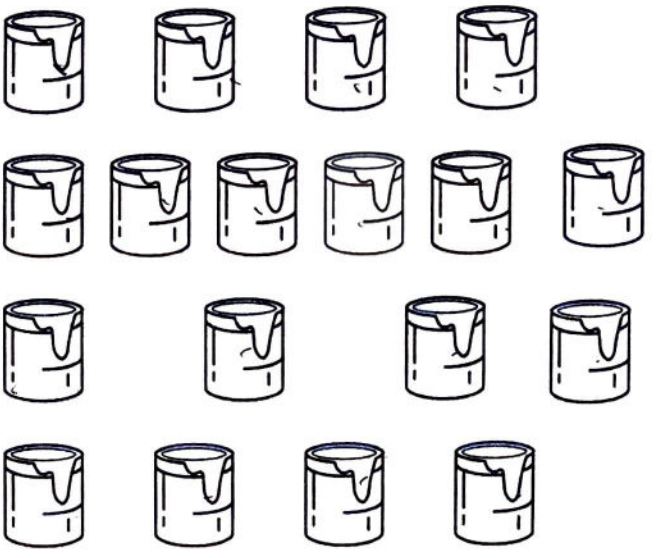

The owner counts these empty pots of paint today.

Yesterday there were 10 empty pots of paint.

c Complete the sentences.

The owner counted ....18..... empty pots of paint today.

The **number** of empty pots today is .....8..... more than the number of empty pots yesterday.

2 marks

passfunctionalskills.co.uk

Q7

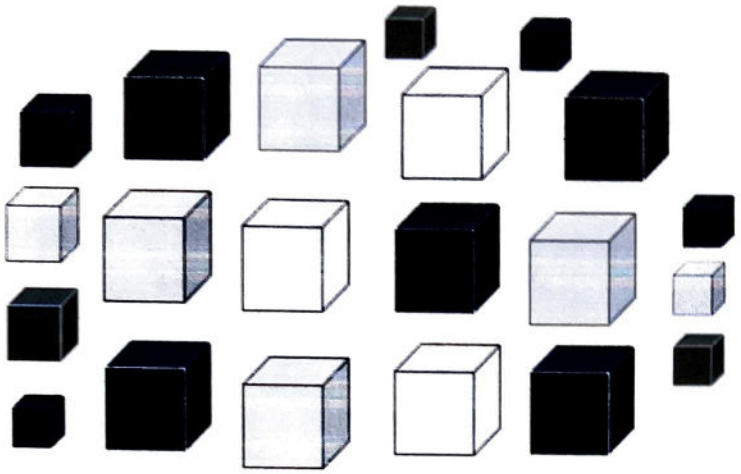

The craft shop sells gift boxes.

Here are the boxes.

The owner asks the shop assistant how many black gift boxes there are in the shop.

a What does the shop assistant tell the owner?

There are.....12..... black gift boxes.

1 mark

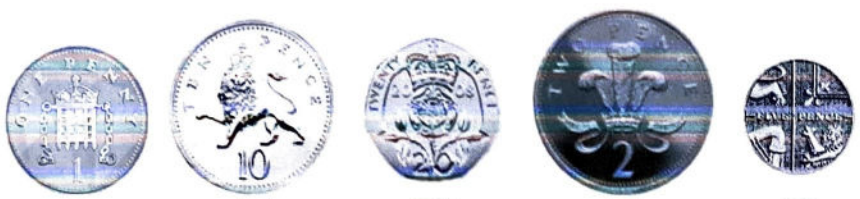

Small gift boxes cost 20p each.

A customer wants to buy one small gift box.

He has these coins.

☐ ☐ ☑ ☐ ☐

b Tick the coin to use to pay for the gift box. **1 mark**

passfunctionalskills.co.uk

8

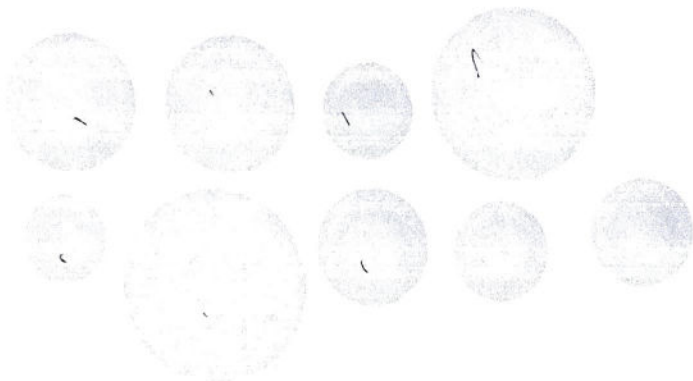

The manager keeps a record of the number of mugs, bowls and plates sold last week.

He starts to draw a tally chart to show this information.

This is the number of plates sold.

Item	Tally
Large mugs	𝍸 𝍸 𝍸

passfunctionalskills.co.uk

The manager wants to know how many more small mugs were sold than large mugs.

b What will you tell her?

Space for working.

10 - 8 = 2

2 marks

The manager also wants to know how many bowls were sold.

c What will you tell her?

Twelve

1 mark

Total marks: 24

End of calculator paper

passfunctionalskills.co.uk

This page is intentionally blank

passfunctionalskills.co.uk

Published by City & Guilds
5-6 Giltspur Street
London
EC1A 9DE
www.cityandguilds.com

City & Guilds is a registered charity established to promote education and training