Write your name here

Surname	Other names

Pearson Edexcel Functional Skills

Centre Number | Candidate Number

Mathematics

Level 2

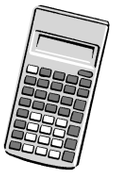

30 April – 4 May 2018

Time: 1 hour 30 minutes

Paper Reference

FSM02/01

You must have:
Pen, calculator, HB pencil, eraser, ruler graduated in cm and mm, protractor, compasses.

Total Marks

My signature confirms that I will not discuss the content of the test with anyone until the end of the 5 day test window.

Signature: _____

Instructions

- Use a **black** ball-point pen.
- **Fill in the boxes** at the top of this page with your name, centre number and candidate number.
- Sign the declaration.
- Answer **all** questions.
- Answer the questions in the spaces provided – *there may be more space than you need.*
- **Calculators may be used.**

Information

- The total mark for this paper is 48.
- The marks for each question are shown in brackets – *use this as a guide to how much time to spend on each question.*
- **You must show clearly how you get your answers because marks will be awarded for your working out.**
- **Check your working and your answers at each stage.**
- ☑ **This sign shows where marks will be awarded for showing your check.**

Advice

- Read each question carefully before you start to answer it.
- Keep an eye on the time.

Turn over ▶

P58650A

©2018 Pearson Education Ltd.

1/1/1/1/1/1

P 5 8 6 5 0 A 0 1 2 0

Pearson

SECTION A: Car trader

Answer all questions in this section.

Write your answers in the spaces provided.

1 Adam works for a car trading company.

He has this information about the number of cars sold by the company in the first six months of 2017

	Jan	Feb	Mar	Apr	May	Jun
Number of cars sold	31	28	46	52	44	62

Adam says

> The mean number of cars sold each month in this period was more than 42
>
> The number of cars sold in June 2017 was more than $\frac{1}{5}$ of the number of cars sold from the beginning of January to the end of June.

(a) Is Adam correct?
Show why you think this. **(4)**

DO NOT WRITE IN THIS AREA
DO NOT WRITE IN THIS AREA
DO NOT WRITE IN THIS AREA
DO NOT WRITE IN THIS AREA
DO NOT WRITE IN THIS AREA
DO NOT WRITE IN THIS AREA

Use the box below to show clearly how you get your answer.

DO NOT WRITE IN THIS AREA
DO NOT WRITE IN THIS AREA
DO NOT WRITE IN THIS AREA
DO NOT WRITE IN THIS AREA
DO NOT WRITE IN THIS AREA
DO NOT WRITE IN THIS AREA

Adam has an annual target to sell 94 cars a year.

Adam gets a bonus if he meets his target.
His bonus is

- 1.75% of the total sales he makes in a year
- an extra £150 for each car he sells over his target.

In 2017 Adam sold 114 cars and the total sales he made were £316 400

Adam thinks he will get a bonus of more than £8000 for 2017

(b) Will Adam get a bonus of more than £8000?

(4)

Use the box below to show clearly how you get your answer.

(Total for Question 1 is 8 marks)

DO NOT WRITE IN THIS AREA
DO NOT WRITE IN THIS AREA
DO NOT WRITE IN THIS AREA
DO NOT WRITE IN THIS AREA
DO NOT WRITE IN THIS AREA
DO NOT WRITE IN THIS AREA

2 Adam offers 3 payment options to car buyers.

The payment options are

A) cash
B) instalments
C) lease.

Adam sold 114 cars last year

- 19 cars with option A
- 57 cars with option B
- the remaining cars with option C.

Adam is going to write a report for his manager.
He needs to show the ratio of the number of cars sold using each payment option in the form A : B : C

Write down the ratio in the form A : B : C
Give the ratio in its simplest form. **(3)**

Use the box below to show clearly how you get your answer.

(Total for Question 2 is 3 marks)

DO NOT WRITE IN THIS AREA
DO NOT WRITE IN THIS AREA
DO NOT WRITE IN THIS AREA
DO NOT WRITE IN THIS AREA
DO NOT WRITE IN THIS AREA
DO NOT WRITE IN THIS AREA

3

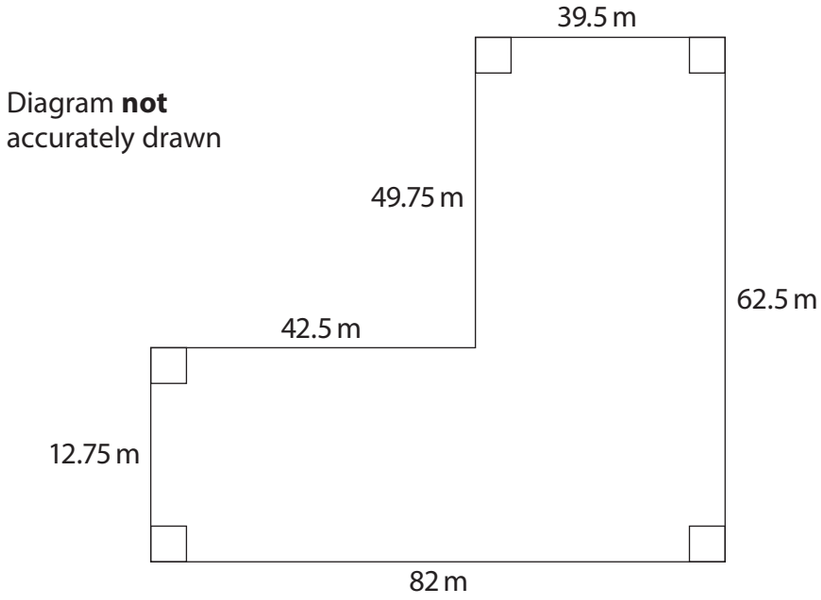

Kali works for a building company.
She needs to put a new surface on the car park of the car trading company.

The diagram shows the section of the car park that needs a new surface.

Kali will cover the whole section of the car park with concrete.
The concrete will be 0.09 m deep.

What is the total volume of concrete Kali will need?
Show a check of your working. **(5)**

DO NOT WRITE IN THIS AREA
DO NOT WRITE IN THIS AREA
DO NOT WRITE IN THIS AREA
DO NOT WRITE IN THIS AREA
DO NOT WRITE IN THIS AREA
DO NOT WRITE IN THIS AREA

Use the box below to show clearly how you get your answer.

Use the box below to show your check.

(Total for Question 3 is 5 marks)

DO NOT WRITE IN THIS AREA
DO NOT WRITE IN THIS AREA
DO NOT WRITE IN THIS AREA
DO NOT WRITE IN THIS AREA
DO NOT WRITE IN THIS AREA
DO NOT WRITE IN THIS AREA

SECTION B: Theatre

Answer all questions in this section.

Write your answers in the spaces provided.

4 Catherine works in a theatre.
She sets the price of tickets for a new show.

Catherine uses this formula to find the price of a ticket for a seat in the stalls.

$$P = \frac{6500}{x + 0.9y}$$

P is the normal price of a ticket for a seat in the stalls (£)
x is the total number of seats in the stalls
y is the total number of seats in the balcony

The theatre has

- 180 seats in the stalls
- 70 seats in the balcony.

On Monday Catherine sells 45 tickets for seats in the stalls to a school.
She charges 60% of the normal ticket price for each seat.

(a) Work out the total amount Catherine should charge the school.

(5)

Use the box below to show clearly how you get your answer.

DO NOT WRITE IN THIS AREA
DO NOT WRITE IN THIS AREA
DO NOT WRITE IN THIS AREA
DO NOT WRITE IN THIS AREA
DO NOT WRITE IN THIS AREA
DO NOT WRITE IN THIS AREA

DO NOT WRITE IN THIS AREA
DO NOT WRITE IN THIS AREA
DO NOT WRITE IN THIS AREA
DO NOT WRITE IN THIS AREA
DO NOT WRITE IN THIS AREA
DO NOT WRITE IN THIS AREA

Catherine checks the formula.
She realises the figure 6500 should have been 6000

(b) What effect does this error have on the price of a ticket for a seat in the stalls?
(1)

Use the box below to write your comment.

Catherine wants to record information about the people who see the new show on Friday.

She wants to know their

- gender (female, male)
- age (16–24, 25 and over)
- rating for the show (excellent, good, poor).

(c) Design a data collection sheet for Catherine.

(3)

DO NOT WRITE IN THIS AREA
DO NOT WRITE IN THIS AREA
DO NOT WRITE IN THIS AREA
DO NOT WRITE IN THIS AREA
DO NOT WRITE IN THIS AREA
DO NOT WRITE IN THIS AREA

Use the box below to show your data collection sheet.

(Total for Question 4 is 9 marks)

DO NOT WRITE IN THIS AREA
DO NOT WRITE IN THIS AREA
DO NOT WRITE IN THIS AREA
DO NOT WRITE IN THIS AREA
DO NOT WRITE IN THIS AREA
DO NOT WRITE IN THIS AREA

5

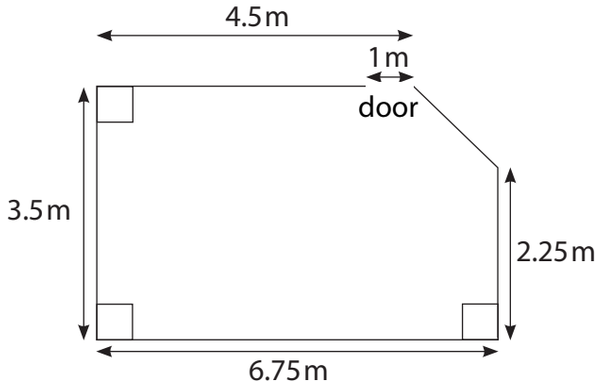

Diagram **not** accurately drawn

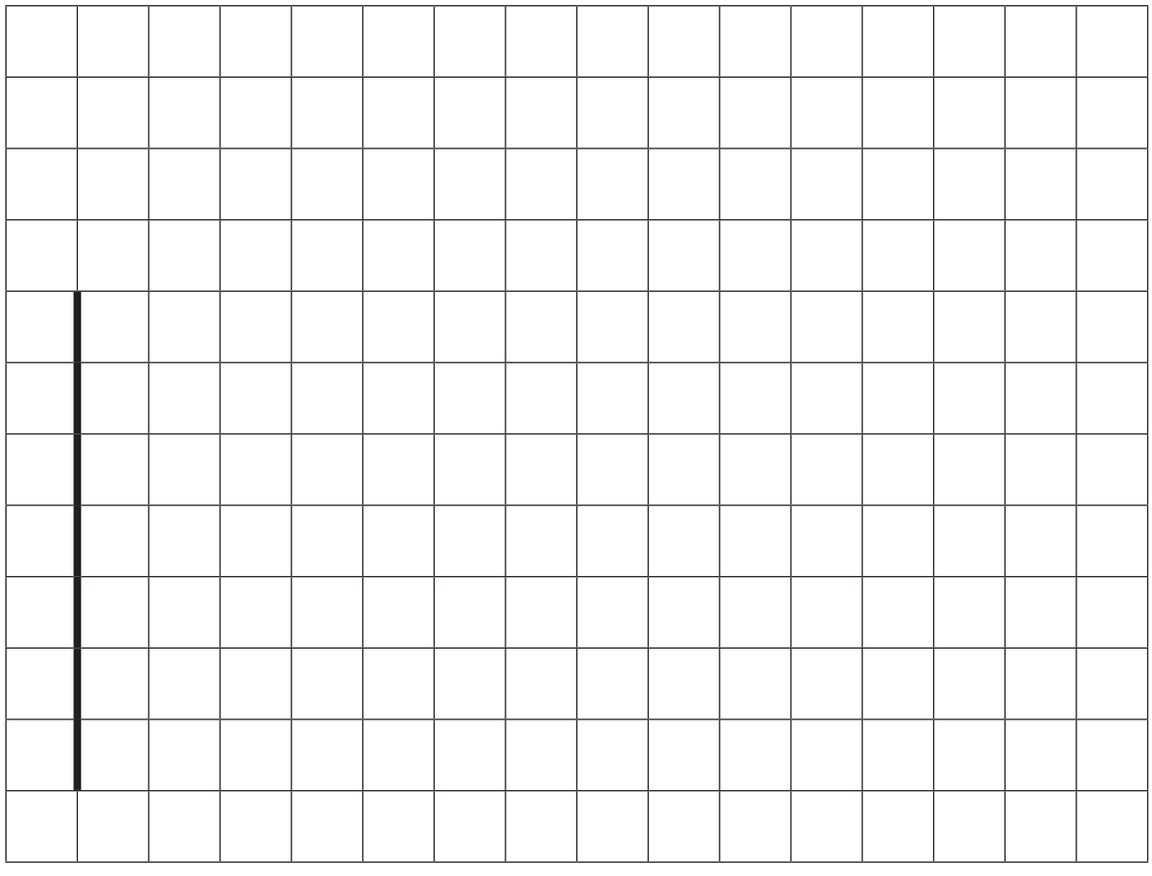

Robin is going to design a new food court for the theatre.

He has this sketch of the space for the new food court.

Robin starts a scale drawing of this space.

Complete the scale drawing for Robin.
Remember to fill in the key. **(4)**

Key 1 square length on the page is _____ m in the food court in the theatre

3.5 m edge

(Total for Question 5 is 4 marks)

DO NOT WRITE IN THIS AREA
DO NOT WRITE IN THIS AREA
DO NOT WRITE IN THIS AREA
DO NOT WRITE IN THIS AREA
DO NOT WRITE IN THIS AREA
DO NOT WRITE IN THIS AREA

6 Catherine sells bags of popcorn at the theatre.
The bags come in three sizes.

small	medium	large
60 g	150 g	250 g
£1.49	£3.99	£5.99

Catherine thinks the medium bag of popcorn is the best value for money.

Is the medium bag of popcorn the best value for money?

(3)

Use the box below to show clearly how you get your answer.

(Total for Question 6 is 3 marks)

DO NOT WRITE IN THIS AREA
DO NOT WRITE IN THIS AREA
DO NOT WRITE IN THIS AREA
DO NOT WRITE IN THIS AREA
DO NOT WRITE IN THIS AREA
DO NOT WRITE IN THIS AREA

SECTION C: Garden party

Answer all questions in this section.

Write your answers in the spaces provided.

7

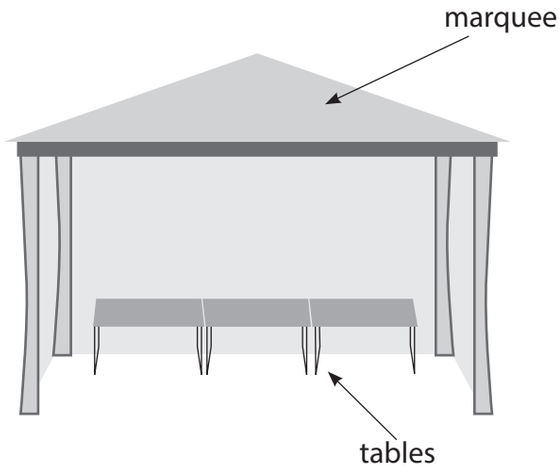

Fez and Zoe are organising a garden party for their wedding anniversary.

Fez wants to hire a marquee for 2 days.

He finds information about some marquees.

marquee	**A**	**B**	**C**
size (L by W)	6 m by 3 m	3 m by 3 m	4 m by 4 m
hire charge per day	£67	£59	£74
delivery and set up	£49.95	£41.99	£39.99

The marquee needs to be big enough to fully cover

- 3 rectangular tables, each 150 cm by 90 cm, joined together along the same edge (short edge or long edge) with no gap between them
- 50 cm free space around the joined tables for people to walk around.

Fez wants to spend the least amount of money for the marquee hire, delivery and set up.

(a) Which marquee should Fez choose?
Show why you think this. **(5)**

DO NOT WRITE IN THIS AREA
DO NOT WRITE IN THIS AREA
DO NOT WRITE IN THIS AREA
DO NOT WRITE IN THIS AREA
DO NOT WRITE IN THIS AREA
DO NOT WRITE IN THIS AREA

Use the box below to show clearly how you get your answer.

DO NOT WRITE IN THIS AREA
DO NOT WRITE IN THIS AREA
DO NOT WRITE IN THIS AREA
DO NOT WRITE IN THIS AREA
DO NOT WRITE IN THIS AREA
DO NOT WRITE IN THIS AREA

Fez needs to organise some food for the party.

There will be 80 people at the party.
A catering company has this offer for hot meals

non-vegetarian	£19.95 per person
vegetarian	£14.95 per person

Special offer
get $\frac{1}{3}$ off your total bill

Fez uses this offer.

He will order vegetarian meals for 49 people and non-vegetarian meals for the remaining people.

Fez has a budget of £1000 for all the meals.

(b) Is £1000 enough for all the meals?

(4)

Use the box below to show clearly how you get your answer.

(Total for Question 7 is 9 marks)

DO NOT WRITE IN THIS AREA
DO NOT WRITE IN THIS AREA
DO NOT WRITE IN THIS AREA
DO NOT WRITE IN THIS AREA
DO NOT WRITE IN THIS AREA
DO NOT WRITE IN THIS AREA

8 Zoe needs to do some things before the party.
This is her list.

- 11:45 am hair appointment at salon (one and a half hours)
- then collect the cake from the bakery (10 minutes)
- finally, buy decorations at the arcade (a quarter of an hour)

She knows that it takes

- 13 minutes to drive from the salon to the bakery
- 12 minutes to drive from the bakery to the arcade
- 16 minutes to drive from the arcade to her home.

These times include time to park her car.

Zoe wants to do all the things on the list and return home by 2:30 pm.

Can Zoe do all the things on the list and return home by 2:30 pm?

(3)

Use the box below to show clearly how you get your answer.

(Total for Question 8 is 3 marks)

DO NOT WRITE IN THIS AREA
DO NOT WRITE IN THIS AREA
DO NOT WRITE IN THIS AREA
DO NOT WRITE IN THIS AREA
DO NOT WRITE IN THIS AREA
DO NOT WRITE IN THIS AREA

9 Zoe prepares some lemonade for the party.

She needs to use $\frac{3}{4}$ of a kilogram of sugar.

Zoe knows that 1 kg is 2.2 pounds.

(a) What is $\frac{3}{4}$ of a kilogram in pounds?
Show a check of your working. **(3)**

Use the box below to show clearly how you get your answer.

Use the box below to show your check.

DO NOT WRITE IN THIS AREA
DO NOT WRITE IN THIS AREA
DO NOT WRITE IN THIS AREA
DO NOT WRITE IN THIS AREA
DO NOT WRITE IN THIS AREA
DO NOT WRITE IN THIS AREA

Fez has 150 balloons in a bag.
There are 43 red balloons, 67 blue balloons and 40 yellow balloons.

Fez takes one balloon at random from the bag.

(b) What is the probability that the balloon he takes will be blue?

(1)

Use the box below to show your answer.

(Total for Question 9 is 4 marks)

TOTAL FOR PAPER IS 48 MARKS

DO NOT WRITE IN THIS AREA
DO NOT WRITE IN THIS AREA
DO NOT WRITE IN THIS AREA
DO NOT WRITE IN THIS AREA
DO NOT WRITE IN THIS AREA
DO NOT WRITE IN THIS AREA

BLANK PAGE

DO NOT WRITE IN THIS AREA
DO NOT WRITE IN THIS AREA
DO NOT WRITE IN THIS AREA